National Aeronautics and Space Administration

Space Faring
The Radiation Challenge

An Interdisciplinary Guide on Radiation and Human Space Flight

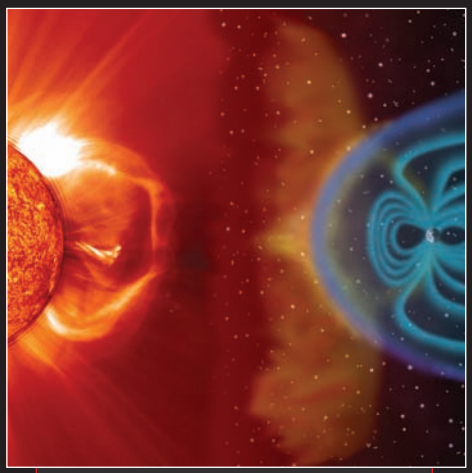

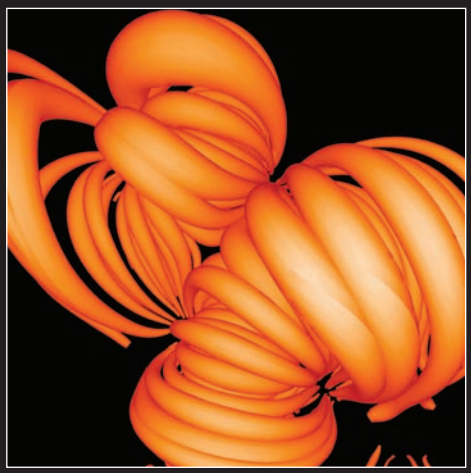

Middle School Educator Guide

Educational Product	
Educators	Grades 6–8

EP-2008-08-120-MSFC

Radiation Educator Guide

Middle School Educator Guide

Prepared by:

Jon Rask, M.S., ARC Education Specialist
Wenonah Vercoutere, Ph.D., NASA ARC Subject Matter Expert
Barbara J. Navarro, M.S., NASA ARC Project Manager
Al Krause, MSFC Education Specialist

Table of Contents

Introduction v
The Lunar Outpost Scenario v
Radiation 1
Pretest Activities 10
Activity 1: Radiation Exposure on Earth 14
Radiation Damage in Living Organisms 24
Activity 2: Modeling Radiation Damaged DNA 32
Protection from Radiation 42
Activity 3: Space Weather Forecasting 46
Applications to Life on Earth: Radiation as a Tool 56
Glossary 61

Introduction

Radiation biology is an interdisciplinary science that examines the biological effects of radiation on living systems. To fully understand the relationship between radiation and biology, and to solve problems in this field, researchers incorporate fundamentals of biology, physics, astrophysics, planetary science, and engineering. The Space Faring: The Radiation Challenge educator guide helps to link these disciplines by providing background, discussion questions, objectives, research questions, and inquiry-based activities to introduce radiation biology into your middle school science classroom. The suggested activities are hands-on investigations that encourage the use of science, mathematics, engineering, technology, problem solving, and inquiry skills. The activities provide a general framework that can be modified based on student needs and classroom resources. This guide is aligned with the National Science Education Standards of Science as Inquiry, Physical Science, and Life Science, and has been organized into the following sections and activities:

1. Radiation: Radiation Exposure on Earth
2. Radiation Damage in Living Organisms: Modeling Radiation-Damaged DNA
3. Protection from Radiation: Space Weather Forecasting
4. Applications to Life on Earth: Radiation as a Tool

The major goal of NASA's Space Radiation Project is to enable human exploration of space without exceeding an acceptable level of risk from exposure to space radiation (for more information, see http://hacd.jsc.nasa.gov/projects/space_radiation.cfm). Space radiation is distinct from common terrestrial forms of radiation. Our magnetosphere protects us from significant exposure to radiation from the sun and from space. Radiation that is emitted from the sun is comprised of fluctuating levels of high-energy protons. Space radiation consists of low levels of heavy charged particles. High-energy protons and charged particles can damage both shielding materials and biological systems. The amount, or dose, of space radiation is typically low, but the effects are cumulative. Solar activity fluctuates, and so the risk of exposure increases with the amount of time spent in space. Therefore there is significant concern for long-term human space travel. Possible health risks include cancer, damage to the central nervous system, cataracts, risk of acute radiation sickness, and hereditary effects. Because there is limited data on human response to space radiation, scientists have developed methods to estimate the risk. This is based on theoretical calculations and biological experimentation. NASA supports research to analyze biological effects at ground-based research facilities where the space radiation environment can be simulated. Research performed at these facilities is helping us to understand and reduce the risk for astronauts to develop biological effects from space radiation, to ensure proper measurement of the doses received by astronauts on the International Space Station (ISS) and in future spacecraft, and to develop advanced materials that improve radiation shielding for future long-duration space exploration on the Moon and possibly on Mars.

For over 35 years, NASA has been collecting and monitoring the radiation doses received by all NASA astronauts who have traveled into space as part of the Gemini, Apollo, Skylab, Space Shuttle, Mir, and ISS programs (for more information, see http://srag-nt.jsc.nasa.gov/). While uncertainties in predicting the nature and magnitude of space radiation biological risks still remain[1], data on the amount of space radiation and its composition are becoming more readily available, and research is helping to identify the biological effects of that radiation.

The Lunar Outpost Scenario

This guide is designed to provide you with information that will be helpful in understanding why radiation research is a crucial component in the development and planning of long-duration human space exploration. To help inspire students in your classroom, we suggest that you provide your students with a scenario that encompasses the radiation biology problems involved with human space exploration of the Moon, including the development of a permanently human-tended lunar outpost, as seen in figure 1[2]. If such an outpost is to be safely constructed and occupied by people from Earth, we must have a complete understanding of how the biological limitations of the human body in the space environment will affect its overall design and operation. To successfully

1 Lancet Oncol 2006; 7:431-35
2 http://spaceflight.nasa.gov/gallery/images/exploration/lunarexploration/html/s89_26097.html

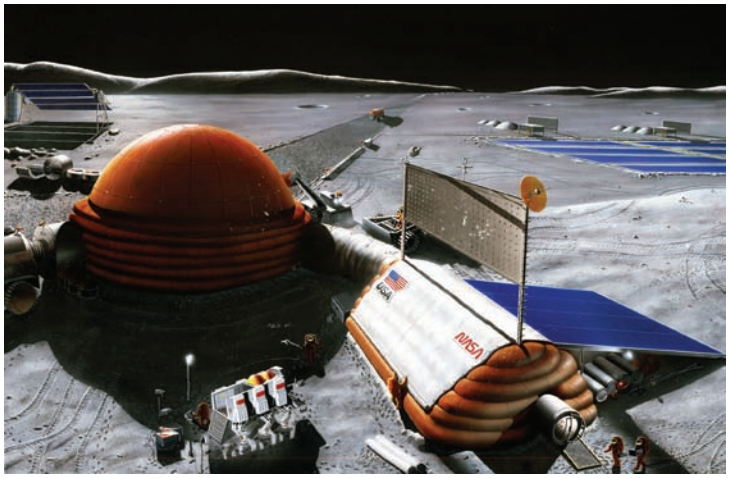

Figure 1: An artist's conception of a future Moon base.

grasp the importance of radiation biology, your students will need a solid understanding of why the radiation encountered in long-duration space exploration is such an enormous challenge to the human body.

A Brief History of Humans on the Moon

It is important to note that the NASA Apollo program was designed to land humans on the Moon and bring them safely back to Earth; it was not designed to establish a permanent presence on the Moon. The duration of the lunar surface missions were very short, largely due to the risks of space radiation exposure and the unpredictable nature of the solar weather.

Between 1969 and 1972, six of the seven lunar landing missions (including Apollo 11, 12, 14, 15, 16, and 17) were successful and enabled 12 astronauts to walk on the Moon. While on the surface, the astronauts carried out a variety of lunar surface experiments designed to study lunar soil mechanics, meteoroids, seismic activity, heat flow, lunar ranging, magnetic field distributions, and solar wind activity. The astronauts also gathered samples and returned to Earth with over 600 pounds of Moon rocks and dust. Since 1972, no human has returned to the Moon.

The table below shows the amount of time astronauts spent on the surface of the Moon during each lunar landing, and the average radiation dose they recieved.

Mission	Total Duration	Lunar Surface Duration	Average Radiation Dose*
Apollo 11	08 days, 03 hrs, 13 mins	21 hrs, 38 mins	0.18 rad
Apollo 12	10 days, 4 hrs, 31 mins	31 hrs, 31 mins	0.58 rad
Apollo 14	09 days, 01 min	33 hrs 31 mins	1.14 rad
Apollo 15	10 days, 01 hr, 11 mins	66 hrs, 54 mins	0.30 rad
Apollo 16	11 days, 01 hr 51 mins	71 hrs, 2 mins	0.51 rad
Apollo 17	12 days, 13 hrs, 51 mins	74 hrs, 59 mins	0.55 rad

* Average radiation dose information can be found on the Life Sciences Data Archive at JSC.[3]

Through these and robotic missions (http://nssdc.gsfc.nasa.gov/planetary/lunar/apollo_25th.html) including the three Russian Luna sample return missions, NASA Lunar Prospector (http://lunar.arc.nasa.gov), and the upcoming Lunar Precursor and Robotic Program (http://lunar.gsfc.nasa.gov), scientists have learned and will continue to learn a great deal about how and when the Moon was formed, how it may have played an important role in the origin of life here on Earth, and the environment, including radiation, on and below the Moon's surface.

3 http://lsda.jsc.nasa.gov/books/apollo/Resize-jpg/ts2c3-2.jpg

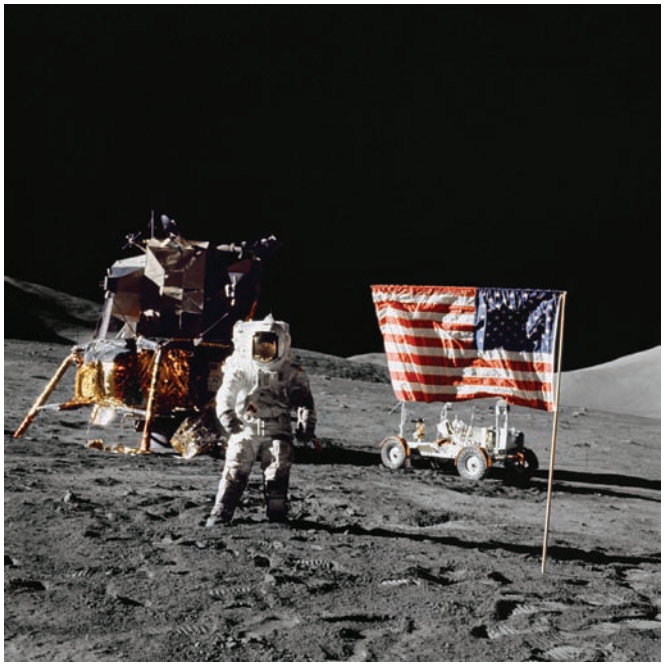

Figure 2: An Apollo astronaut explores the lunar surface.

Future Lunar Colonization

Ask your students questions intended to prompt them into thinking about what biological requirements must be met for successful long-term human exploration of the Moon.[4] Consider what limitations the human body presents in such an endeavor. Start by asking: "If you had to prepare for future lunar colonization, what would you need and need to know in order to accomplish this task safely?" To establish a permanently inhabited lunar outpost, your team will need to understand how the space radiation environment affects living systems.

Exploring the surrounding lunar landscape (see figure 2) and traveling to remote locations on the Moon may also be part of the activities lunar explorers will perform. Remind your students that there are unknowns about the proposed long-duration exploration of the Moon. Students will need to understand the hazards of solar and cosmic radiation, their impact on materials and the human body, the radiation environment on the surface of the Moon, and the amount of radiation to which astronauts can be exposed.

Another important concept for students to understand is space weather. Space weather refers to the conditions and processes occurring in space that have the potential to affect spacecraft or people in the space environment. Space weather processes include changes in the interplanetary magnetic field, coronal mass ejections, disturbances in the Earth's magnetic field, and changes in the solar wind (energy that flows from the Sun in the form of particles like protons or electromagnetic radiation). Help is needed in deciding the best time to travel in space, and which materials should be used for the spacesuits, spacecraft, and habitation units on the Moon. To provide useful planning and launch date recommendations, students will also need to understand how the Sun's activity affects the radiation environment in the solar system.

4 http://quest.nasa.gov/lunar/outpostchallenge/index.html

Radiation

What Is Radiation?

Radiation is a form of energy that is emitted or transmitted in the form of rays, electromagnetic waves, and/or particles. In some cases, radiation can be seen (visible light) or felt (infrared radiation), while other forms like x-rays and gamma rays are not visible and can only be observed directly or indirectly with special equipment. Although radiation can have negative effects both on biological and mechanical systems, it can also be carefully used to learn more about each of those systems.

The motion of electrically charged particles produces electromagnetic waves. These waves are also called "electromagnetic radiation" because they radiate from the electrically charged particles. They travel through empty space as well as through air and other substances. Scientists have observed that electromagnetic radiation has a dual "personality." Besides acting like waves, it acts like a stream of particles (called photons) that has no mass. The photons with the highest energy correspond to the shortest wavelengths and vice versa. The full range of wavelengths (and photon energies) is called the electromagnetic spectrum (shown in figure 3). The shorter the wavelength, the more energetic the radiation and the greater the potential for biological harm.

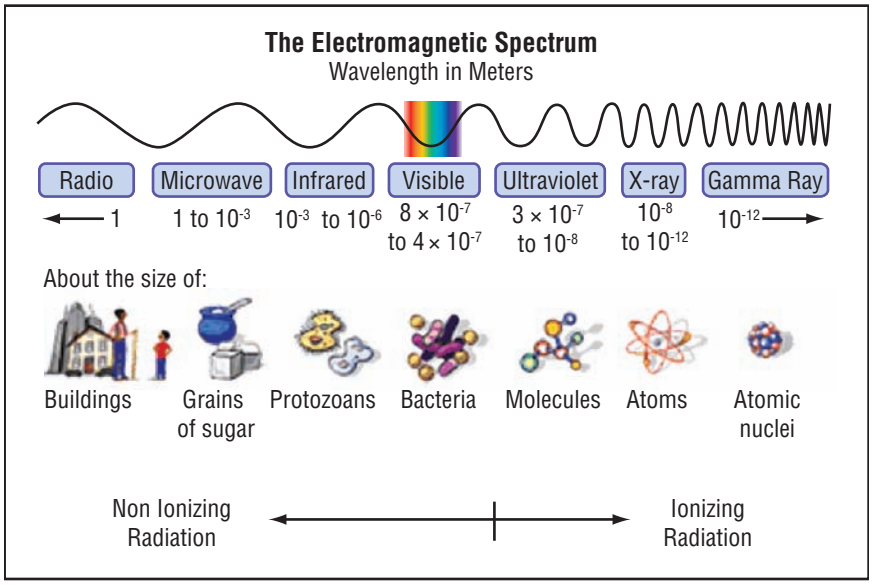

Figure 3: The Electromagnetic Spectrum

On Earth we are protected from much of the electromagnetic radiation that comes from space by Earth's atmosphere and magnetic field. Most radiation is unable to reach the surface of the Earth except at limited wavelengths, such as the visible spectrum, radio waves, some ultraviolet wavelengths, and some high-energy ionizing radiation. As we rise through the atmosphere, climb a high mountain, take a plane flight, or go to the ISS or to the Moon, we rapidly lose the protection of the atmosphere.

Where Does Radiation Come From?

In our daily lives we are exposed to electromagnetic radiation through the use of microwaves, cell phones, and diagnostic medical applications such as x-rays. In addition to human-created technologies that emit electromagnetic radiation such as radio transmitters, light bulbs, heaters, and gamma ray sterilizers (tools that kill microbes in fresh or packaged food), there are many naturally occurring sources of electromagnetic and ionizing radiation. These include radioactive elements in the Earth's crust, radiation trapped in the Earth's magnetic field, stars, and other astrophysical objects like quasars or galactic centers.

Earth's biggest source of radiation is the Sun. The Sun emits all wavelengths in the electromagnetic spectrum. The majority is in the form of visible, infrared, and ultraviolet radiation (UV). Occasionally, giant explosions called solar flares and coronal mass ejections (CME) occur on the surface of the Sun and release massive amounts of energy out into space in the form of x-rays, gamma

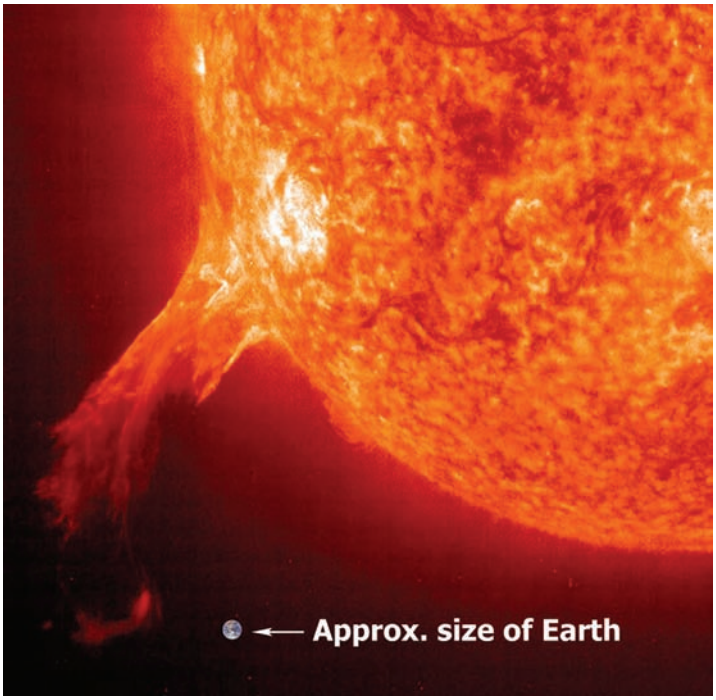

Figure 4: Erupting CME from the surface of the Sun.

rays, and streams of protons and electrons called solar particle events (SPE).[5] A robotic spacecraft called the Solar and Heliospheric Observatory (SOHO) captured an erupting CME from the surface of the Sun in the image in figure 4[6]. Note the Earth inset at the approximate scale of the image. These CME can have serious consequences on astronauts and their equipment, even at locations that are far from the Sun.

What Are the Different Kinds of Radiation?

Radiation can be either non-ionizing (low energy) or ionizing (high energy). Ionizing radiation consists of particles or photons that have enough energy to ionize an atom or molecule by completely removing an electron from its orbit, thus creating a more positively charged atom. Less energetic non-ionizing radiation does not have enough energy to remove electrons from the material it traverses. Examples of ionizing radiation include alpha particles (a helium atom nucleus moving at very high speeds), beta particles (a high-speed electron or positron), gamma rays, x-rays, and galactic cosmic radiation (GCR). Examples of non-ionizing radiation include radio frequencies, microwaves, infrared, visible light, and ultraviolet light. While many forms of non-ionizing and ionizing radiation have become essential to our everyday life, each kind of radiation can cause damage to living and non-living objects, and precautions are required to prevent unnecessary risks.

5 http://solarscience.msfc.nasa.gov/CMEs.shtml
6 http://www.nasa.gov/vision/universe/solarsystem/perfect_space_storm.html

Why Is Ionizing Radiation More Dangerous Than Non-Ionizing Radiation?

While non-ionizing radiation is damaging, it can easily be shielded out of an environment as is done for UV radiation. Ionizing radiation, however, is much more difficult to avoid. Ionizing radiation has the ability to move through substances and alter them as it passes through. When this happens, it ionizes (changes the charge of) the atoms in the surrounding material with which it interacts. Ionizing radiation is like an atomic-scale cannonball that blasts through material, leaving significant damage behind. More damage can also be created by secondary particles that are propelled into motion by the primary radiation particle. The particles associated with ionizing radiation are categorized into three main groups relating to the source of the radiation: trapped radiation belt particles (Van Allen Belts), cosmic rays, and solar flare particles.[7]

What Is Galactic Cosmic Radiation?

Galactic Cosmic Radiation, or GCR, comes from outside the solar system but primarily from within our Milky Way galaxy. In general, GCR is composed of the nuclei of atoms that have had their surrounding electrons stripped away and are traveling at nearly the speed of light. Another way to think of GCR would be to imagine the nucleus of any element on the periodic table from hydrogen to uranium. Now imagine that same nucleus moving at an incredibly high speed. The high-speed nucleus you are imagining is GCR. These particles were probably accelerated within the last few million years by magnetic fields of supernova remnants (but not the supernova explosion itself). The giant expanding clouds of gas and magnetic fields that remain after a supernova can last for thousands of years.[8] During that time, cosmic rays were probably accelerated inside them. The action of the particles bouncing back and forth in the magnetic field of the supernova remnant randomly causes some of the particles to gain energy and become cosmic rays.[9] Eventually they build up enough speed that the remnant can no longer contain them and they escape into the galaxy. As they travel through the very thin gas of interstellar space, some of the GCR interacts with the gas and emits gamma rays. Detection of that reaction is how we know that GCR passes through the Milky Way and other galaxies.

The GCR permeates interplanetary space and is comprised of roughly 85% hydrogen (protons), 14% helium, and about 1% high-energy and highly charged ions called HZE particles. An HZE is a heavy ion having an atomic number greater than that of helium and having high kinetic energy. Examples of HZE particles include carbon, iron, or nickel nuclei (heavy ions). Though the HZE particles are less abundant, they possess significantly higher ionizing power, greater penetration power, and a greater potential for radiation-induced damage.[10] GCR is extremely damaging to materials and biology. In general, we are largely shielded from GCR on Earth because of our planet's atmosphere and magnetic field, whereas the Moon is not shielded from GCR because it lacks a global magnetic field and atmosphere.

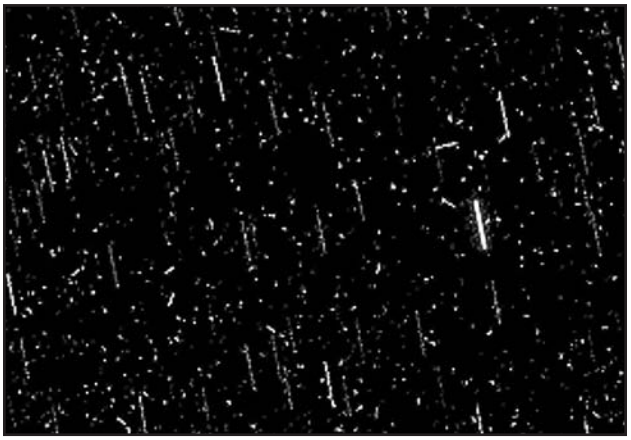

Figure 5: GCR appear as dots in this image. Image credit: NASA.

In summary, GCR are heavy, high-energy ions of elements that have had all their electrons stripped away as they journeyed through the galaxy at nearly the speed of light. They can cause the ionization of atoms as they pass through matter and can pass practically unimpeded through a typical spacecraft or the skin of an astronaut. The GCR are a dominant source of radiation that must be dealt with aboard current spacecraft and future space missions within our solar system. Because these particles are affected by the Sun's magnetic field, their average intensity is highest during the period of minimum sunspots when the Sun's magnetic field is weakest and less able to deflect them. Also, because GCR are difficult to shield against and occur on each space mission, they are often more hazardous than occasional solar particle events.[11] Figure 5 shows GCR falling onto the surface of Mars. GCR appear as faint white dots, whereas stars appear as white streaks.

7 http://see.msfc.nasa.gov/ire/iretech.htm
8 http://helios.gsfc.nasa.gov/gcr.html
9 http://imagine.gsfc.nasa.gov/docs/science/know_l1/cosmic_rays.html
10 http://hrp.jsc.nasa.gov/?viewFile=program/srp
11 www.spaceflight.nasa.gov/spacenews/factsheets/pdfs/radiation.pdf

Are We Protected from Space Radiation on Earth?

Yes, but not entirely. Life on Earth is protected from the full impact of solar and cosmic radiation by the magnetic fields that surround the Earth and by the Earth's atmosphere. The Earth also has radiation belts caused by its magnetic field. The inner radiation belt or Van Allen Belt consists of ionizing radiation in the form of very energetic protons—by-products of collisions between GCR and atoms of Earth's atmosphere. The outer radiation belts contain ions and electrons of much lower energy. As we travel farther from Earth's protective shields we are exposed to the full radiation spectrum and its damaging effects.[12]

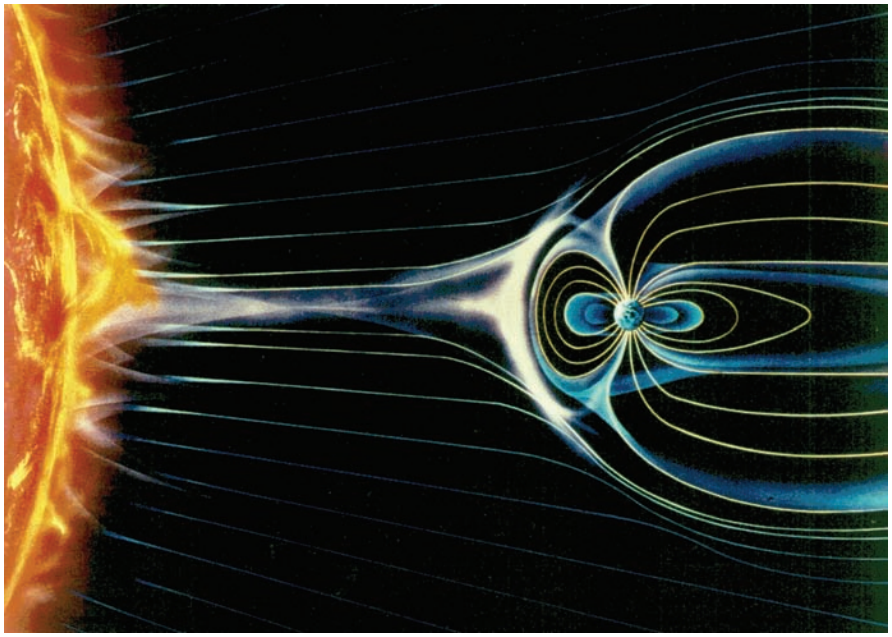

Figure 6: Van Allen Belts.

In addition to a protective atmosphere, we are also lucky that Earth has a magnetic field. It shields us from the full effects of the solar wind and GCR. Without this protection, Earth's biosphere might not exist as it does today, or would be at least limited to the subsurface. The small blue torus near the Earth in figure 6[13] is the approximate location of the Van Allen Belts, where high-energy radiation is trapped.

Image Credit: NASA.

12 http://www-istp.gsfc.nasa.gov/Education/Iradbelt.html
13 http://science.msfc.nasa.gov/ssl/pad/solar/images/sunearth_lg.gif

What Factors Determine the Amount of Radiation Astronauts Receive?

There are three main factors that determine the amount of radiation that astronauts receive. They include:[14]

- Altitude above the Earth – at higher altitudes the Earth's magnetic field is weaker, so there is less protection against ionizing particles, and spacecraft pass through the trapped radiation belts more often.
- Solar cycle – the Sun has an 11-year cycle, which culminates in a dramatic increase in the number and intensity of solar flares, especially during periods when there are numerous sunspots.
- Individual's susceptibility – researchers are still working to determine what makes one person more susceptible to the effects of space radiation than another person. This is an area of active investigation.

Does Space Weather Affect Astronauts?

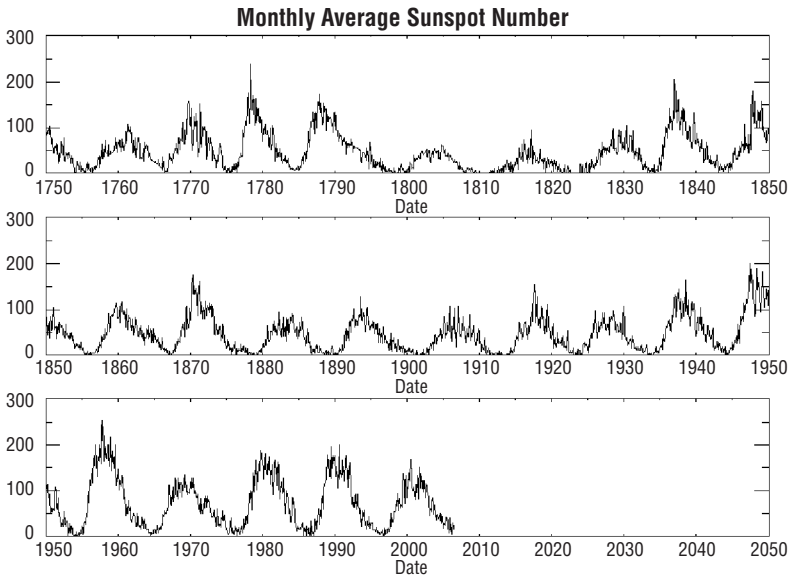

Figure 7: The sunspot cycle of the Sun.

Absolutely. Space weather is closely related to solar activity and this is important for astronauts traveling through space. Scientists have discovered that over an 11-year cycle the number of sunspots increase and decrease as shown in figure 7.[15] Interestingly, the Sun is slightly brighter when there are many sunspots. During one of these periods, the Sun is more actively producing SPE and CME so the amount of radiation in the solar system is slightly increased. The number of CMEs varies with the solar cycle, going from about one per day at solar minimum, up to two or three per day at solar maximum. Although scientists can predict that the Sun can produce more SPE and CME during this period, they are unable to determine specifically when SPE and CME will occur.

Image credit: NASA.

14 www.spaceflight.nasa.gov/spacenews/factsheets/pdfs/radiation.pdf
15 http://solarscience.msfc.nasa.gov/images/zurich.gif

Because the levels of protection vary, the radiation environments vary between planets and moons, even at different places on the surface of individual planets. The ISS has well-shielded areas. In addition, astronauts and the ISS itself are largely protected by the Earth's magnetic field because it is in low Earth orbit. In contrast, during a deep space journey to the Moon (240,000 miles or 385,000 kilometers away) or Mars (35,000,000 miles or 56,300,000 kilometers away at closest approach), astronauts and their vehicles will venture far outside of the 30,000-mile radius of the Earth's protective magnetic shield. For any future long-duration deep-space exploration, radiation levels will be so high that specially designed storm shelters will be needed to protect astronauts from receiving deadly doses of radiation during high SPE/CME periods. For safe operations on the Moon or when traveling to Mars, a coordinated system of satellites will be needed to monitor space weather to help warn astronauts when it is necessary to go into their shelters.[16] This is because, although increases and decreases in overall solar activity can be fairly well predicted over an 11-year cycle, there are unexpected short-term events like solar flares, SPE, and CME that cannot be predicted, which would put a crew in great danger.

How Is Radiation Measured?

There are several properties of radiation that must be considered when measuring or quantifying radiation. These include the magnitude of radioactivity of the source, the energy of the radiation itself, the amount of radiation in the environment, and the amount of radiation energy that is absorbed. Collectively, these properties determine the nature of the radiation itself. It is very important to understand that equal doses of different kinds of radiation are not equally damaging. To account for the difference, radiation dose is expressed as "dose equivalent." Table 1 summarizes each parameter:

Table 1: Dose equivalent chart.

Parameter	Radioactivity	Absorbed Dose	Dose Equivalent*	Exposure (for x-rays and gamma rays only)	Energy
Definition	Rate of radiation emission (transformation or disintegration) from a radioactive substance	Energy imparted by radiation per unit mass onto an absorbing material	Expression of dose in terms of its biological effect	Quantity that expresses the ability of radiation to ionize air and thereby create electric charges that can be collected and measured	The capacity to do work
Common Units Measurement Label	curie (Ci) 1 Ci = 37 GigaBq (this is a large amount)	rad 1 rad = 100 ergs/g	rem	roentgen (R)	joule (J)
International System of Units (SI) Measurement Label	becquerel (Bq) 1 Bq = 1 event of radiation emission per second (this is a very small amount)	Gray (Gy) 1 Gy = 100 rad	sievert (Sv) 1 Sv = 100 rem (this is a large dose) 1 Gy air dose equivalent = 0.7 Sv 1 R ≈ 10 mSv of tissue dose	coulomb/kilogram (C/kg) 1 R = 2.58×10^{-4} C/kg air	electronvolts (eV)

*DE = Absorbed Dose × Quality Factor (Q), where Q depends on the type of radiation
Q = 1 for gamma, x-ray, or beta radiation; Q = 20 for alpha radiation

When measuring radiation energy another consideration is that equal doses of all types of ionizing radiation do not produce the same harmful biological effects. In particular, alpha particles (the nuclei of the helium atom) exert more damage than do beta particles, gamma rays, and x-rays for a given absorbed dose depositing their energy thousands of times more effectively. While lower energy electrons can pass through the spacing between DNA strands without interacting, some high-energy heavy ions produce an ionization trail so intense that it can kill nearly every cell it traverses (see the radiation damage in the living organisms section for more detail).

16 http://marsprogram.jpl.nasa.gov/spotlight/odyssey-mission-success.html

To account for the difference in harmful effects produced by different types of ionizing radiation, radiation dose is expressed as dose equivalent. The unit of dose equivalent is the sievert (Sv). The dose in Sv is equal to "absorbed dose" multiplied by a "radiation weighting factor" that was previously known as the Quality Factor (Q). Historically, x-rays have been used as the standard reference radiation against which all other types of radiation have been compared so the weighting factor for x-rays and gamma rays is 1. Since alpha particles cause 20 times the damage of a similar dose of x-rays or gamma rays, they have a Q of 20.

Some books use the rem to measure dose equivalent. One Sv, or 100 rem of radiation, is presumed, for the purpose of radiation protection, to have the same biological consequences as 1 Gray (Gy) of x-rays. Although there are exceptions, in general when radiation energy is transferred, the deposited energy (absorbed dose) is closely related to the energy lost by the incident particles.[17] The energy imparted is expressed in the unit Gy, which is equivalent to one joule of radiation energy absorbed per kilogram of organ or tissue weight. However, it should be noted that an older unit — the rad — is still frequently used to express absorbed dose; one Gy is equal to 100 rad.

Are There Radiation Exposure Limits?

Yes. The specific organ and career exposure limits are determined by one's age and gender. The typical average dose for a person is about 360 mrems per year, or 3.6 mSv, which is a small dose. However, International Standards allow exposure to as much as 5,000 mrems (50 mSv) a year for those who work with and around radioactive material. For spaceflight, the limit is higher. The NASA limit for radiation exposure in low-Earth orbit is 50 mSv/year, or 50 rem/year. Note that the values are lower for younger astronauts as seen in table 2. Since it is presumed that, although they may live longer than older astronauts, exposure to larger amounts of radiation early in their careers could present greater health risks during old age.

Table 2: Exposure limits for NASA astronauts.

Career Exposure Limits for NASA Astronauts by Age and Gender*				
Age (years)	25	35	45	55
Male	1,500 mSv	2,500 mSv	3,250 mSv	4,000 mSv
Female	1,000 mSv	1,750 mSv	2,500 mSv	3,000 mSv

* Please visit the website for more information on radiation exposure limits. [18]

The career depth equivalent dose limit is based upon a maximum 3% lifetime excess risk of cancer mortality. The total equivalent dose yielding this risk depends on gender and age at the start of radiation exposure. Assume that a younger person can be exposed to less radiation because they have more life to live, and therefore a longer chance to develop subsequent health problems. Table 3 compares the specific exposure limits between the general public and astronauts. Astronauts who spend three months in the ISS will be subjected to over three times the maximum recommended dosage of radiation for one year.

17 For example, high-energy electrons produced by charged particles traversing a cell may escape, to deposit their energy in other locations, outside the cell. At low dose rates, only one or a few particles are likely to traverse a cell. The energy deposited in the cell is less than the energy lost by the particles. However, when a large number of particles are present, then electrons generated outside the cell may compensate for those that are lost. Thus, the concept of absorbed dose incorporates many assumptions and approximations.

18 http://srag.jsc.nasa.gov/Publications/TM104782/techmemo.htm

Table 3: Radiation penetration and exposure limits.

Depth of Radiation Penetration and Exposure Limits for Astronauts and the General Public (in mSv)				
	Exposure Interval	Blood Forming Organs (5 cm depth)	Eyes (0.3 cm depth)	Skin (0.01 cm depth)
Astronauts	30 Days	250	1,000	1,500
	Annual	500	2,000	3,000
	Career	1,000-4,000	4,000	6,000
General Public	Annual	1	1,500	50

Table 4 compares and contrasts various missions and their durations with the observed radiation dose:

Table 4: Missions and radiation dose.

Mission Type	Radiation Dose
Space Shuttle Mission 41-C (8-day mission orbiting the Earth at 460 km)	5.59 mSv
Apollo 14 (9-day mission to the Moon)	11.4 mSv
Skylab 4 (87-day mission orbiting the Earth at 473 km)	178 mSv
ISS Mission (up to 6 months orbiting Earth at 353 km)	160 mSv
Estimated Mars mission (3 years)	1,200 mSv

Crews aboard the Space Station receive an average of 80 mSv for a six-month stay at solar maximum (the time period with the maximum number of sunspots and a maximum solar magnetic field to deflect the particles) and an average of 160 mSv for a six-month stay at solar minimum (the period with the minimum number of sunspots and a minimum solar magnetic field). Although the type of radiation is different, 1 mSv of space radiation is approximately equivalent to receiving three chest x-rays. On Earth, we receive an average of 2 mSv every year from background radiation alone.[19]

19 www.spaceflight.nasa.gov/spacenews/factsheets/pdfs/radiation.pdf

How Does the Radiation Environment on Earth Compare to the Radiation Environment on the Moon and Mars?

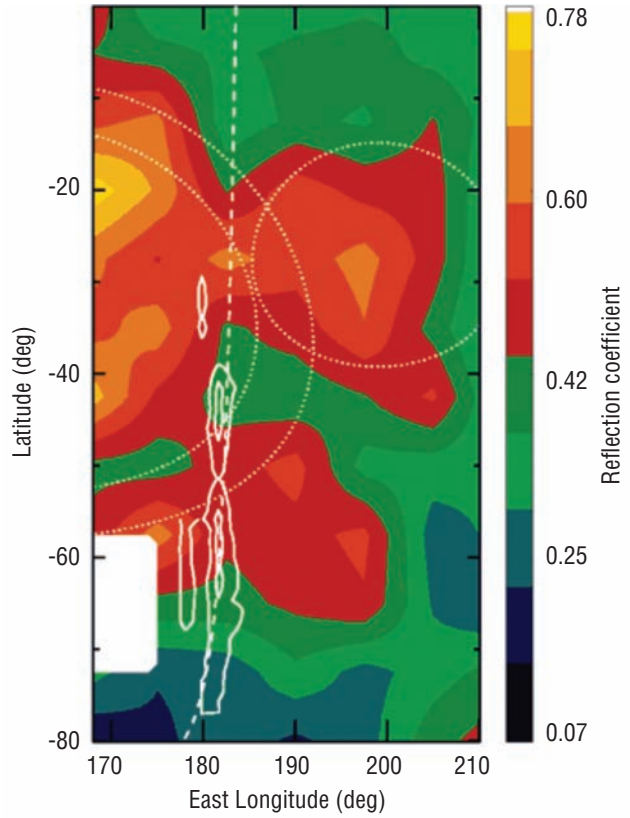

Figure 8: Magnetic fields on the moon.

NASA has collected a variety of radiation and environmental data from the Moon and Mars. During the Lunar Prospector mission, NASA scientists discovered that there are some areas of the Moon that have a weak magnetic field. Magnetic fields have the ability to deflect small amounts of radiation. Locations with these fields are slightly more protected and might be candidate sites for bases on the Moon. Mars also has similar magnetic fields, though greater than those of the Moon. As shown in figure 8, the strongest magnetic fields on the Moon are located at ≈20˚S, 170˚E and ≈43˚S, 170˚E. The Lunar Reconnaissance Orbiter will continue to measure magnetic fields on the Moon beginning in 2008.

Image credit: NASA.

The Moon and Mars are still extremely vulnerable to the effects of space radiation in spite of localized magnetic fields. They do not have global magnetic fields like those of Earth. As a result, their surfaces are not shielded from SPE that erupt from the surface of the Sun. In addition, the GCR that permeates interstellar space can freely bombard the surface of the Moon and Mars.

Finally, the Moon and Mars do not have dense atmospheres. Although Mars has an extremely thin atmosphere composed primarily of carbon dioxide, it is not thick enough to shield it from most cosmic radiation. The Moon essentially lacks an atmosphere altogether.

In order to minimize radiation exposure, people living on the Moon or Mars will need to limit the time they spend outside in their spacesuits and the distance they travel from their protective habitats. The total amount of radiation that astronauts receive will greatly depend upon solar activity, their location with respect to planetary magnetic fields, and the amount and type of radiation shielding used in habitats and spacecraft. Radiation exposure for astronauts aboard the ISS in Earth orbit is typically equivalent to an annualized rate of 20 to 40 rems (200–400 mSv).[20] The average dose-equivalent rate observed on a previous Space Shuttle mission was 3.9 µSv/hour, with the highest rate at 96 µSv/hour, which appeared to have occurred while the Shuttle was in the South Atlantic Anomaly region of Earth's magnetic field (1 Sv = 1,000 mSv = 1,000,000 µSv).[21]

For a six-month journey to Mars an astronaut would be exposed to roughly 300 mSv, or a total of 600 mSv for the round-trip. If we assume that the crew would spend 18 months on the surface while they wait for the planets to realign to make the journey back to Earth possible, they will be exposed to an additional 400 mSv, for a grand total exposure of about 1,000 mSv. Note that an astronaut repeating the same journey on multiple occasions could receive less or more radiation each time, if they are in the line of a CME or SPE.

20 http://hrp.jsc.nasa.gov/?viewFile=program/srp
21 http://www.nasa.gov/mission_pages/station/science/experiments/BBND.html

Name: _____ **Date:** _____

Pretest Activity: Ionizing, Non-Ionizing, or Both?

The following objects and medical procedures produce or use radiation. Your task is to classify items 1-16 as using or producing ionizing radiation, non-ionizing radiation, or both. Place an "✗" in the column that correctly identifies the type of radiation produced or used for each. Finally, circle the picture of those that emit particle radiation.

1. 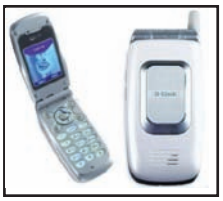
2. 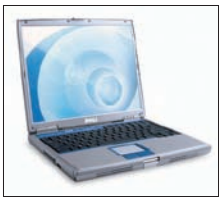
3. 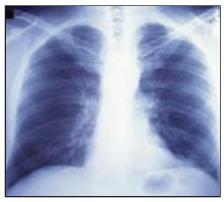
4. 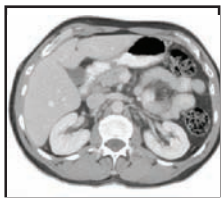
5. 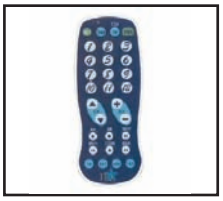
6. 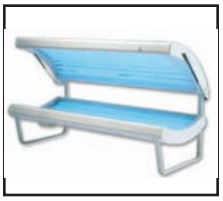
7. 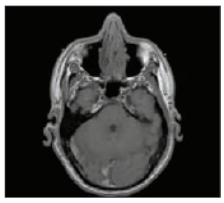
8. 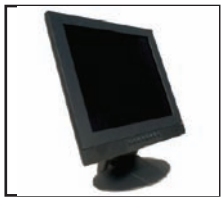
9. 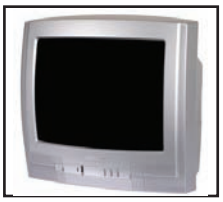
10. 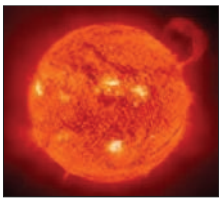
11. 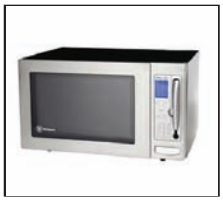
12. 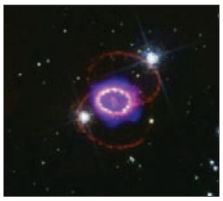
13. 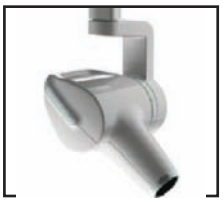
14. 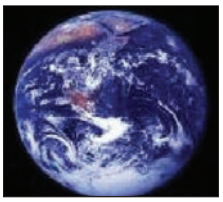
15. 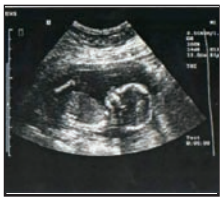
16. 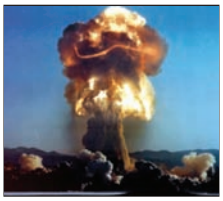

Object or Medical Procedure	Type of Radiation Produced or Used		
	Ionizing	Non-Ionizing	Both
1. Cell phone			
2. Laptop computer			
3. Chest x-ray			
4. Abdomen CT scan*			
5. Remote Control			
6. Tanning Bed			
7. Skull MRI*			
8. Flat Panel Screen			
9. Television (tube type)			
10. Sun			
11. Microwave			
12. Supernova			
13. Dental x-ray machine			
14. Earth			
15. Ultrasound of a baby			
16. Atomic bomb			

*CT = Computed Tomography
*MRI = Magnetic Resonance Image

Name: _____ **Date:** _____

Pretest Activity: Ionizing, Non-Ionizing, or Both? Answers

The following objects and medical procedures produce or use radiation. Your task is to classify items 1-16 as using or producing ionizing radiation, non-ionizing radiation, or both. Place an "✗" in the column that correctly identifies the type of radiation produced or used for each. Finally, circle the picture of those that emit particle radiation.

1. 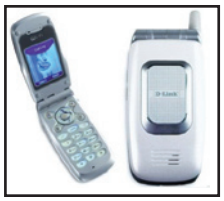
2. 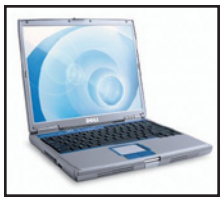
3. 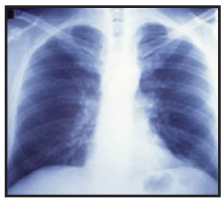
4. 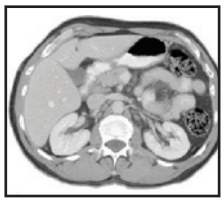
5. 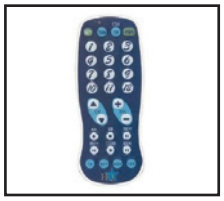
6. 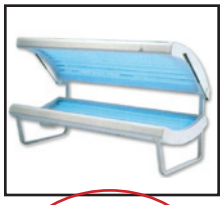
7. 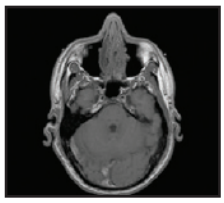
8. 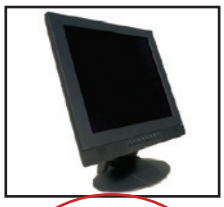
9. 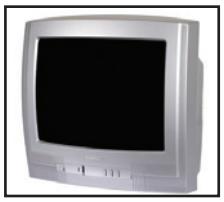
10. 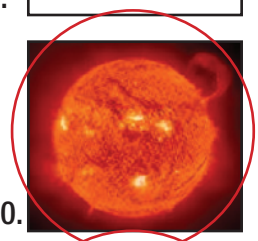
11. 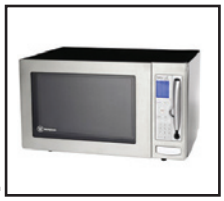
12. 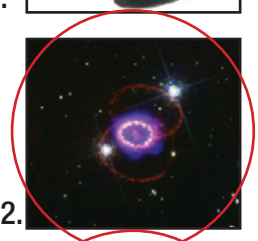
13. 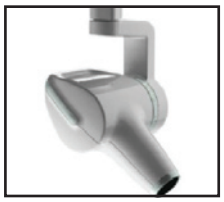
14. 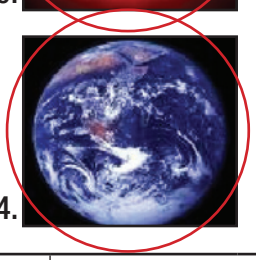
15. 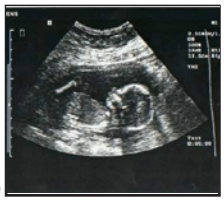
16. 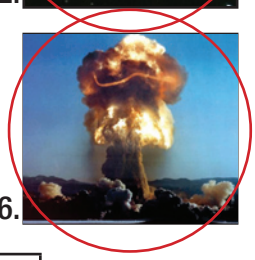

Object or Medical Procedure	Type of Radiation Produced or Used		
	Ionizing	Non-Ionizing	Both
1. Cell phone		✗	
2. Laptop computer		✗	
3. Chest x-ray	✗		
4. Abdomen CT scan*	✗		
5. Remote Control		✗	
6. Tanning Bed		✗	
7. Skull MRI*		✗	
8. Flat Panel Screen		✗	
9. Television (tube type)			✗
10. Sun			✗
11. Microwave		✗	
12. Supernova			✗
13. Dental x-ray machine	✗		
14. Earth			✗
15. Ultrasound of a baby		✗	
16. Atomic bomb			✗

*CT = Computed Tomography
*MRI = Magnetic Resonance Image

Name: _____ **Date:** _____

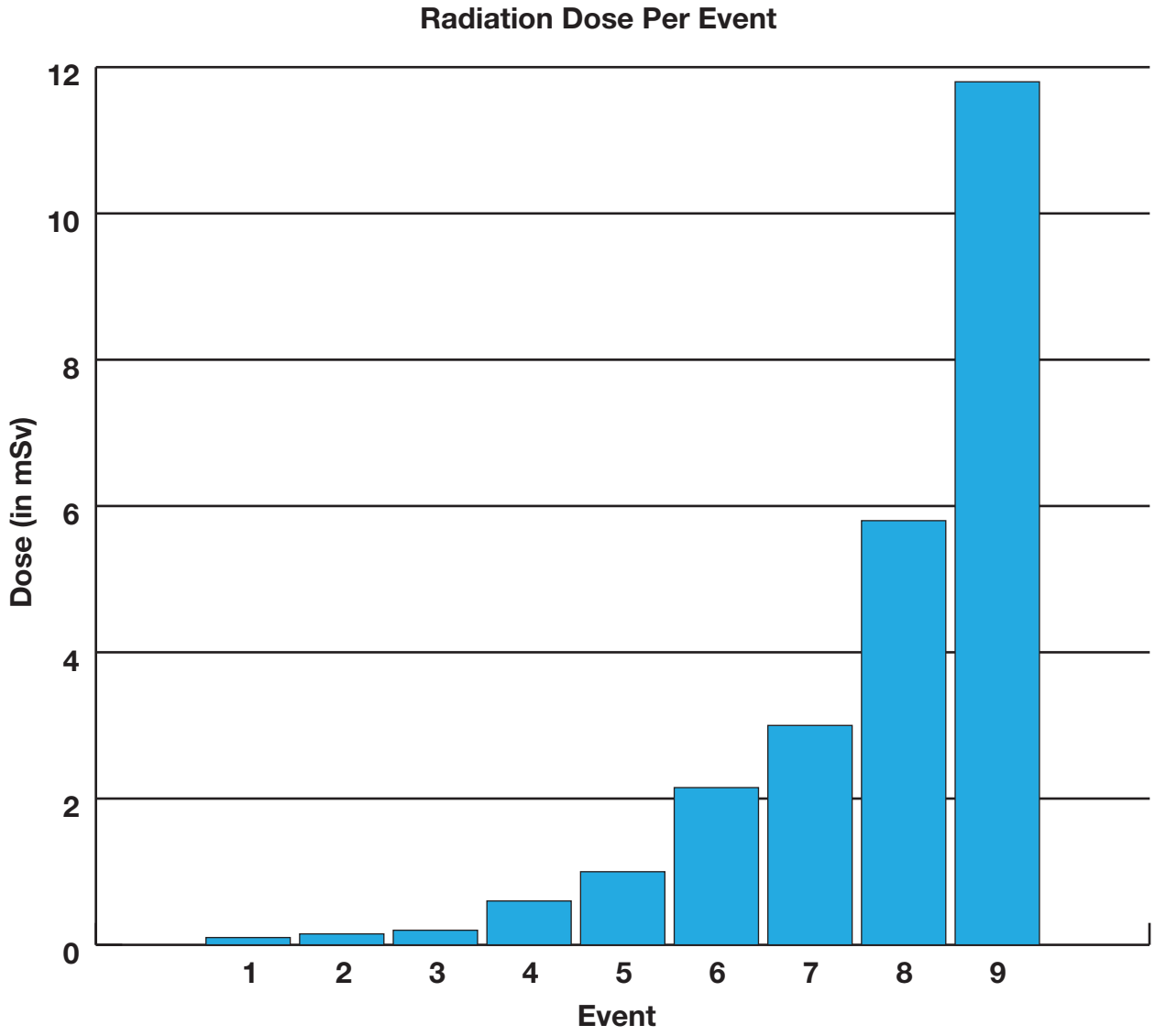

Pretest Activity: Matching Radiation Doses – Directions: The bars in the graph below compare nine different radiation doses received during events A through I. Your task is to write the correct letter of the event in the line below the bar that represents the radiation dose for that event. The letter choices of the events are:

(A) Nine days on the Moon
(B) One single CAT scan of body
(C) One single chest x-ray
(D) Eight days on the Space Shuttle
(E) A single dental x-ray exposure to your arm, hand, foot or leg
(F) A single upper GI x-ray
(G) A single skull/neck x-ray
(H) A single pelvis/hip x-ray
(I) One year of normal radiation on Earth

Answers: _____ _____ _____ _____ _____ _____ _____ _____ _____

Name: _____ **Date:** _____

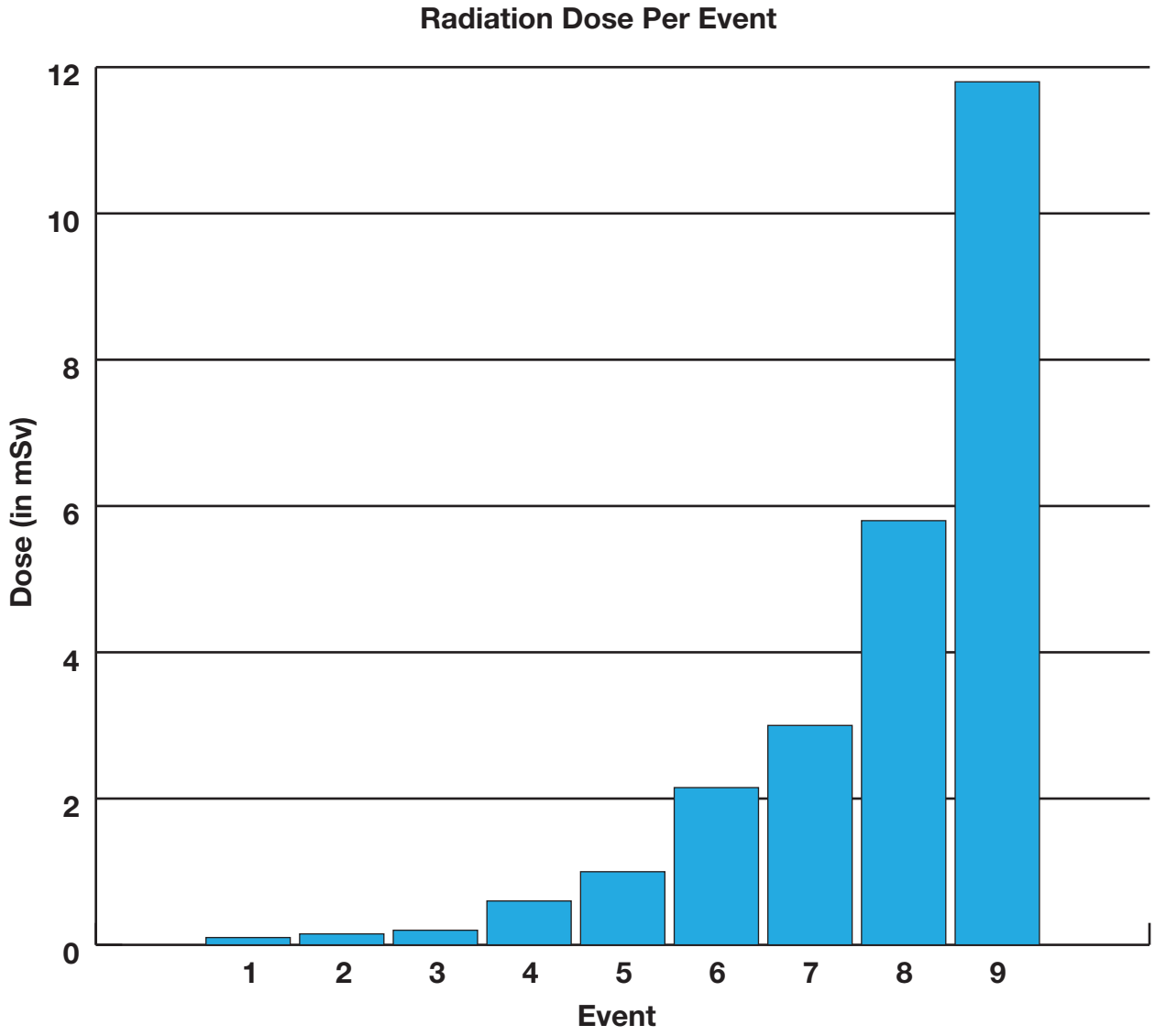

Pretest Activity: Matching Radiation Doses–Answers: The bars in the graph below compare nine different radiation doses received during events A through I. Your task is to write the correct letter of the event in the line below the bar that represents the radiation dose for that event. The letter choices of the events are:

(A) Nine days on the Moon
(B) One single CAT scan of body
(C) One single chest x-ray
(D) Eight days on the Space Shuttle
(E) A single dental x-ray exposure to your arm, hand, foot or leg
(F) A single upper GI x-ray
(G) A single skull/neck x-ray
(H) A single pelvis/hip x-ray
(I) One year of normal radiation on Earth

Answers: E C G H B F I D A

Activity I: Radiation Exposure on Earth

In Activity I, students will use worksheets to determine their average annual radiation dose here on Earth.

Background

Radiation is a form of energy that is emitted or transmitted in the form of rays, electromagnetic waves, and/or particles. In some cases, radiation can be seen (visible light) or felt (infrared radiation), while other forms like x-rays and gamma rays are not visible and can only be observed directly or indirectly with special equipment. Although radiation can have negative effects both on biological and mechanical systems, it can also be carefully used to learn more about each of those systems.

On Earth we are protected from much of the electromagnetic radiation that comes from space by Earth's atmosphere and magnetic field. Most radiation is unable to reach the surface of the Earth except at limited wavelengths, such as the visible spectrum, radio waves, some ultraviolet wavelengths, and some high-energy ionizing radiation. As we rise through the atmosphere, climb a high mountain, take a plane flight, or go to the International Space Station (ISS) or to the Moon, we rapidly lose the protection of the atmosphere and magnetic field.

Please see the introduction for more background about radiation.

Objectives:

By the end of this lesson, the students will be able to:

- Explain that radiation exposure on Earth is determined mainly by where people live, how people live (lifestyle), and by the medical procedures people have experienced.
- Determine their average annual radiation dose here on Earth.
- Describe some medical procedures that increase their radiation exposure.
- Explain the difference between acute and chronic radiation exposure.
- Compare their radiation exposure to an astronaut's radiation exposure.

Research Question:

How does your radiation exposure compare to an astronaut's radiation exposure, and why are they different?

Discussion Questions:

Regarding a human-tended lunar outpost, have students discuss in detail how and why radiation might affect the total duration astronauts can stay on the Moon. Other possible topics for discussion include:

- What are the different kinds of radiation?
- What units are used to describe radiation exposure?
- What is your annual radiation exposure?
- How does your radiation exposure compare to an Apollo 14 astronaut (use chart)?
- Are you exposed to radiation when watching TV?
- How does your altitude (height above sea level) affect your radiation exposure?
- What are some examples of medical procedures that are high in radiation?
- Does where you live on the Earth affect your radiation exposure?
- Does the Earth give off radiation?
- How can you reduce the amount of radiation you are exposed to?
- Why is radiation exposure more for ISS astronauts than for Space Shuttle astronauts?
- What kind of health effects due to radiation might Moon and Mars explorers experience?

National Education Standards[22]:

Unifying Concepts and Processes
- Systems, order, and organization
- Evidence, models, and explanation

Science in Personal and Social Perspectives
- Natural hazards
- Personal health
- Science and technology in society

Physical Science
- Transfer of energy

Earth and Space Science
- Structure of the Earth system

Materials:

Provide to the students the spaceflight radiation examples chart (Chart I), the acute radiation exposure chart that gives examples of health effects (Chart II), a short glossary of terms, and the Radiation Exposure on Earth worksheet. Show the comparison of radiation examples (Chart III and graphs) to students so they can visualize the differences between them.
Note: 1 Sv = 1,000 mSv.

Time allotment: 90 – 120 minutes

References:

1. The chart for calculating a personal radiation dose was derived in part from the American Nuclear Society's brochure titled Personal Radiation Dose.

   The primary sources for this information are National Council on Radiation Protection and Measurements Reports: #92 Public Radiation Exposure from Nuclear Power Generation in the United States (1987); #93 Ionizing Radiation Exposure of the Population of the United States (1987); #94 Exposure of the Population in the United States and Canada from Natural Background Radiation (1987); #95 Radiation Exposure of the U.S. Population from Consumer Products and Miscellaneous Sources, (1987); and #100 Exposure of the U.S. Population from Diagnostic Medical Radiation (1989).

2. The Environmental Protection Agency has established Radiation Protection Programs that are responsible for preparing regulations and guidance on protective limits. Health effects are the central focus in establishing the limits. This site explains the topics that the EPA considers.
   http://www.epa.gov/radiation/understand/health_effects.htm

3. For more information about radiation health affects, also see:
   http://srag.jsc.nasa.gov/SpaceRadiation/FAQ/FAQ.cfm

Going Further:

For additional research opportunities, have students investigate:
- Case studies of radiation exposure in people from the workplace, cell phones, nuclear explosions, radon, or nuclear power plant meltdowns.
- The concept of "half-life."
- NASA's use of radiation facilities at Brookhaven National Lab and Loma Linda University.
- The history of the discovery of radiation, and the scientists Marie Curie and Pierre Curie.

---

22 National Science Education Standards, Center for Science, Mathematics, and Engineering Education (CSMEE), National Academy of Sciences, National Academy Press, Washington, DC., 1996, ISBN 0-309-05326-9.

Chart I. Spaceflight Radiation Examples	
Human Spaceflight Mission Type	**Radiation Dose**
Space Shuttle Mission 41-C (8-day mission orbiting the Earth at 460 km)	5.59 mSv
Apollo 14 (9-day mission to the Moon)	11.4 mSv
Skylab 4 (87-day mission orbiting the Earth at 473 km)	178 mSv
International Space Station (ISS) Mission (up to 6 months orbiting Earth at 353 km)	160 mSv
Estimated Mars mission (3 years)	1200 mSv

Note: units of exposure on this chart are in milliSieverts (mSv). 1 Sv = 1000 mSv.

Chart II. Examples of Health Effects from Acute Radiation Exposure		
Exposure (mSv)	**Acute Health Effects***	**Time to Onset (without treatment)**
Less than 100	No detectable health effects	
Above 100	Cell and chromosomal (DNA) damage	hours
Above 1,000	Nausea, vomiting, diarrhea: prodromic syndrome	1 to 2 days
Above 1,500	Damage to blood-forming organs: hematopoietic syndrome; possible death	≈1 month
3,000	50% death from hematopoietic syndrome	in 30 to 60 days
10,000	Destruction of intestinal lining	
	Internal bleeding	
	Death	1-2 weeks
20,000	Damage to central nervous system	
	Loss of consciousness	minutes
	Death	hours to days

Note: units of exposure on this chart are in Sieverts (Sv). 1 Sv = 1,000 mSv.
* The acute effects in this table are cumulative. For example, a dose that causes damage to bone marrow will produce changes in blood chemistry and be accompanied by nausea. At a certain threshold every individual will experience these kinds of effects, which include nausea, skin reddening, sterility, and cataract formation.

Chart III. Comparison of Radiation Doses	
Description	**Exposure (mSv)**
A single dental, arm, hand, foot, or leg x-ray	0.01
A single chest x-ray	0.06
A single skull/neck x-ray	0.2
A single pelvis/hip x-ray	0.65
A single CAT scan of body	1.1
A single upper GI x-ray	2.45
One year of normal radiation on Earth (approximate)	3.0
8 days on the Space Shuttle	5.59
9 days on the Moon	11.4
6 months on the International Space Station	160
Lowest dose received during 1945 Hiroshima bomb	200
Estimated dose for a 3-year round trip for a Mars Mission	1,200

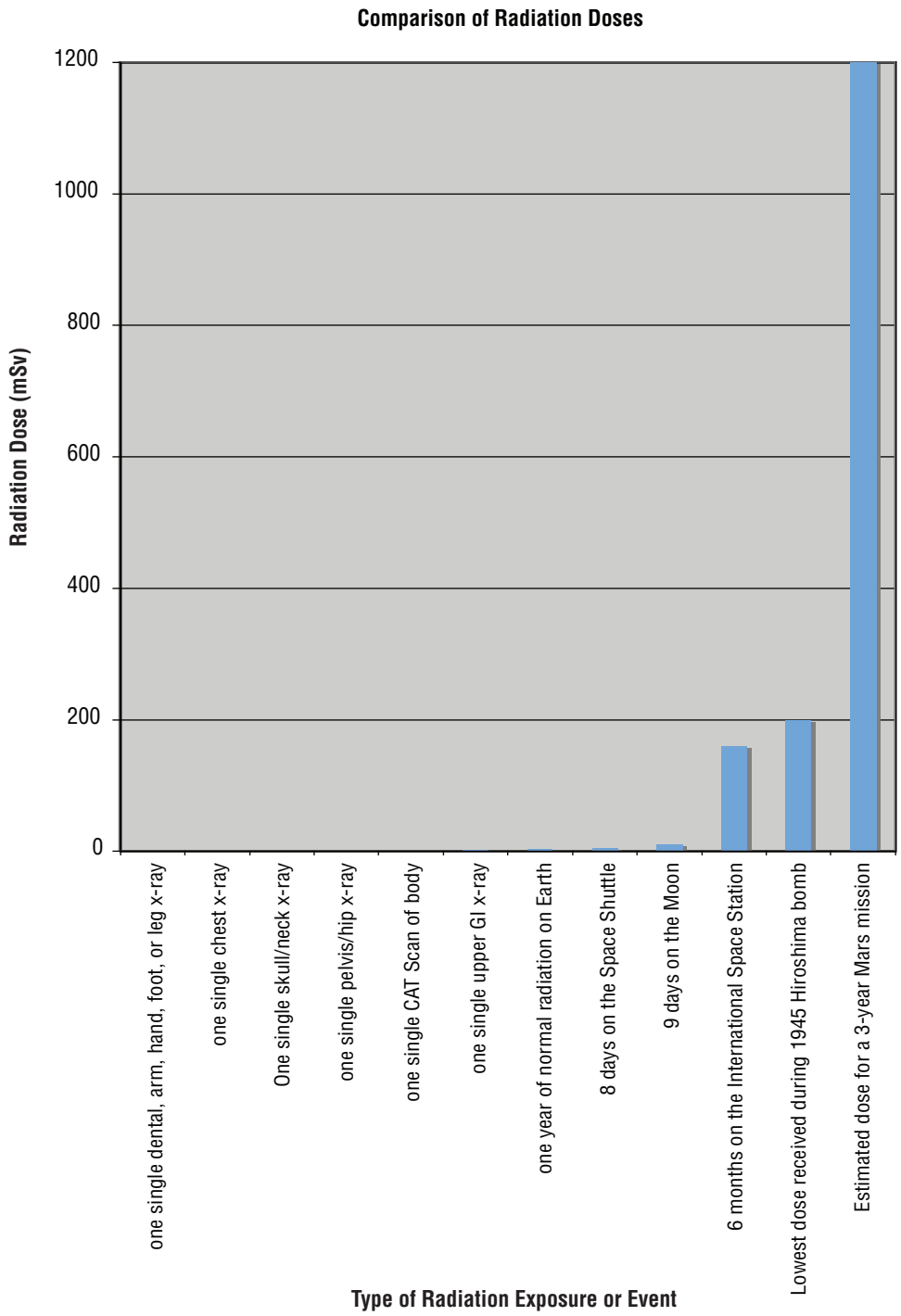

Graph 1: A comparison of radiation doses.

Note: The items in Chart III are plotted in Graph 1 (see next page).

Radiation Exposure on Earth

Name: _____ **Date:** _____

Directions: **Estimate your annual radiation dose by adding together the amount of radiation you are exposed to from common sources of radiation.** Place the value from the "Common Sources of Radiation" column (middle column) that corresponds to your situation in the "Annual Dose" column (right column). All values are in milliSieverts (mSv). Add all of the numbers in the right column to determine your total estimated annual radiation dose. Answer the discussion questions.

Factors	Common Sources of Radiation		Annual Dose
Where You Live	**Cosmic Radiation (from outer space)** Exposure depends on your elevation (how much atmosphere is above you to block radiation).		_____mSv
	Elevation (average cities' data from the United States Geological Survey website: http://www.usgs.gov)	**Value (mSv)**	
	Sea level (New York, Philadelphia, Houston, Baltimore, Boston, New Orleans, Jacksonville, Seattle)	0.26	
	1-1,000 feet (Chicago, Detroit, San Diego, Dallas, Minneapolis, St. Louis, Indianapolis, San Francisco, Memphis, Washington, DC, Milwaukee, Cleveland, Columbus, Atlanta)	0.28	
	1,001-2,000 feet (Phoenix, Pittsburgh, San Jose, Oklahoma City)	0.31	
	2,001-3,000 feet (Las Vegas, Los Angeles, Honolulu, Tucson)	0.35	
	3,001-4,000 feet (El Paso)	0.41	
	4,001-5,000 feet (Salt Lake City)	0.47	
	5,001-6,000 feet (Denver, Albuquerque)	0.52	
	6,001-7,000 feet	0.66	
	7,001-8,000 feet	0.79	
	8,001-9,000 feet	0.96	
	Terrestrial Radiation (from the ground) • If you live in a state that borders the Gulf of Mexico or Atlantic Ocean, add 0.16 mSv. • If you live in the Colorado Plateau area (around Denver), add 0.63 mSv. • If you live anywhere else in the continental U.S., add 0.30 mSv.		_____mSv
	House Construction • If you live in a stone, adobe, brick, or concrete building, add 0.07 mSv.		_____mSv
	Power Plants • If you live within 50 miles of a nuclear power plant, add 0.0001 mSv. (For locations of nuclear power plants, visit the United States Nuclear Regulatory Commision website: http://www.nrc.gov/info-finer/reactor) • If you live within 50 miles of a coal-fired power plant, add 0.0003 mSv.		_____mSv
Food Water Air	**Internal Radiation (average values)** • From food (most food has naturally occurring radioactive Carbon-14 and Potassium-40) and from water (radon dissolved in water). • From air (radon emanating from the ground).		_____0.40/mSv _____2.00/mSv
Total	Add all the values for your annual radiation dose in the third column.		_____mSv

Factors	Common Sources of Radiation		Annual Dose
Total (page 1)	Transfer the total from the previous page onto this line.		_____mSv
How You Live	**Add the following values if they apply to you:**		
	Live near a weapons test fallout site	0.01 mSv	_____mSv
	Jet plane travel	0.005 mSv per hour in the air (total for all flights in one year)	_____mSv
	If you have porcelain crowns or false teeth	0.0007 mSv per tooth/ crown (2 crowns = 0.0014 mSv)	_____mSv
	If you wear a luminous wrist-watch	0.0006 mSv	_____mSv
	If you watch TV	0.01 mSv	_____mSv
	If you use a computer screen	0.01 mSv	_____mSv
	If you have a smoke detector	0.00008 mSv	_____mSv
	If you use a gas camping lantern	0.002 mSv	_____mSv
	If you smoke	160.0 mSv	_____mSv
Medical Tests	**Medical diagnostic tests performed on you this year (per procedure)**		
	Extremity x-ray (arm, hand, foot, or leg)	0.01 mSv (if you had two x-rays, then = 0.02 mSv)	_____mSv
	Dental x-ray	0.01 mSv	_____mSv
	Chest x-ray	0.06 mSv	_____mSv
	Pelvis/hip x-ray	0.65 mSv	_____mSv
	Skull/neck x-ray	0.20 mSv	_____mSv
	Upper gastro-intestinal x-ray	2.45 mSv	_____mSv
	CAT scan (head and body)	1.1 mSv	_____mSv
	Nuclear medicine (e.g. thyroid scan)	0.14 mSv	_____mSv
Total Annual Dose	Add up all of the numbers in the third column of this page. This is your annual radiation dose on Earth.		_____mSv

Name: _____ **Date:** _____

Measuring Your Radiation Discussion Questions:

(1a) How do you think your annual radiation dose will compare to your classmates and teacher? What leads you to that conclusion?

(1b) Why should humans be concerned about radiation on Earth?

(1c) Identify groups of people who may be more concerned about radiation than others.

(1d) What is your annual radiation exposure in mSv? _____

(2) How does your radiation exposure compare to an Apollo 14 astronaut? How does it compare to an International Space Station astronaut? Why are the radiation dose values for each mission different (use Chart I)?

(3) Are you exposed to radiation when watching TV? Explain.

(4) Why does your altitude affect your radiation exposure? How?

(5) What are some examples of medical procedures that are high in radiation?

(6) Does where you live on the Earth affect your radiation exposure? Why?

(7) What is the difference between acute and chronic radiation exposure?

(8) How could you reduce the amount of radiation you are exposed to?

(9) Why is radiation exposure more for ISS astronauts than Space Shuttle astronauts?

(10) If astronauts were exposed to an acute radiation dose of 1,010 mSv from a CME while exploring on the Moon, what kinds of health effects might they experience? (use Chart II)

(11) How does your radiation exposure compare to an astronaut's radiation exposure, and why are they different? Give three reasons.

(12) Describe three things that affect the magnitude of a radiation dose.

Answer Key Measuring Your Radiation Discussion Questions:

(1a) How do you think your annual radiation dose will compare to your classmates and teacher? What leads you to that conclusion?

This will vary from student to student and area to area.

(1b) Why should humans be concerned about radiation on Earth?

Radiation causes damage to biological systems and can be potentially harmful (if exposed to large enough doses).

(1c) Identify groups of people who may be more concerned about radiation than others.

People that smoke, live at higher altitudes, are exposed to more medical procedures that use radiation.

(1d) What is your annual radiation exposure in mSv? _____

This will vary from student to student and area to area.

(2) How does your radiation exposure compare to an Apollo 14 astronaut? How does it compare to an International Space Station astronaut? Why are the radiation dose values for each mission different (use Chart I)?

Student exposure to radiation will be less than Apollo 14 and ISS astronauts. The values for each mission in Chart I are higher because astronauts are exposed to more radiation than we are on Earth. The altitude of the mission, the mission duration, and the time frame relative to the sun spot cycle also affect how much radiation astronauts receive. Notice that the longest missions (in places outside of Earth's protective atmosphere and magnetic field) have the highest radiation doses.

(3) Are you exposed to radiation when watching TV?

Yes.

(4) Why does your altitude affect your radiation exposure? How?

Yes—as altitude increases, the amount of radiation you will be exposed to also increases.

(5) What are some examples of medical procedures that are high in radiation?

Diagnostic procedures: upper gastrointestinal X-ray, mid-gastro-intestinal x-ray (esophagus, stomach, and small intestine, usually done following a barium milkshake), CAT scan; therapeutic procedures: external exposure, where a beam of x-rays, gamma rays, or electrons are directed at a tumor, or internal exposure, where sealed radioactive sources are inserted into a tumor to produce a highly focused dose designed to destroy the tumor.

(6) Does where you live on the Earth affect your radiation exposure? Why?

Yes. If your altitude increases, so does your radiation exposure; different areas of the Earth also have more naturally occurring radiation.

(7) What is the difference between acute and chronic radiation exposure?

Acute exposure is short-term, high-level exposure to radiation. The effects of acute radiation exposure become more severe as the exposure increases. Health effects from acute exposure to radiation usually appear quickly. The physical response is called radiation sickness, or radiation poisoning. Chronic exposure is long-term, low-level exposure to radiation. Higher levels of radiation exposure make these health effects more likely to occur, but do not influence the type or severity of the effect. Examples of health effects from chronic radiation damage include cancer, leukemia, and genetic changes.

(8) How could you reduce the amount of radiation you are exposed to?

You can reduce your exposure by, for example, living at low altitudes, and away from other radiation sources, limit the number of medical procedures that use radiation, and don't smoke.

(9) Why is radiation exposure more for ISS astronauts than Space Shuttle astronauts?

The duration of spaceflight missions for ISS astronauts is longer than Space Shuttle astronauts, therefore, they are exposed to much more radiation.

(10) If astronauts were exposed to an acute radiation dose of 1,010 mSv from a CME while exploring on the Moon, what kinds of health effects might they experience?

Radiation sickness and prodromic syndrome (nausea, vomiting, diarrhea).

(11) How does your radiation exposure compare to an astronaut's radiation exposure, and why are they different? Give three reasons.

Answers will vary, but student exposure values will be less than that of an astronaut. Astronauts have higher radiation exposure values because they are outside of earth's protective atmosphere, outside of the majority of Earth's protective magnetic field (when exploring the Moon or Mars), and they are also exposed to more galactic cosmic radiation. Overall, astronauts are exposed to more of the electromagnetic radiation and particle radiation from both the sun and extrasolar sources.

(12) Describe three things that affect the magnitude of a radiation dose.

There are many things that affect the magnitude of a radiation dose. For example, proximity to the source of radiation (how close or far from the source), duration you are exposed to the radiation (chronic or acute exposure), type of radiation (whether it is particle or electromagnetic radiation), and whether or not you are shielded from the radiation all affect the magnitude of a radiation dose.

Radiation Damage in Living Organisms

As we have discussed, space radiation can penetrate habitats, spacecraft, equipment, spacesuits, and even astronauts themselves. The interaction of ionizing radiation with living organisms can lead to harmful health consequences such as tissue damage, cancer, and cataracts in space and on Earth. The underlying cause of many of these effects is damage to deoxyribonucleic acid (DNA). The degree of biological damage caused by ionizing radiation depends on many factors such as radiation dose, dose rate, type of radiation, the part of the body exposed, age, and health. In this section, we will discuss the risks and symptoms of space radiation exposure including how and why this radiation causes damage, and how the body works to repair the damage. We will also discuss how scientists study the effects of radiation on living organisms, and why this research is important to NASA.

Why Is NASA Studying the Biological Effects of Radiation?

NASA wants to keep astronauts safe and healthy during long-duration space missions. To accomplish this challenging task, NASA has identified four significant health risks due to radiation that must be well understood to enable the development of effective countermeasures. The risks are described in the NASA Bioastronautics Critical Path Roadmap, and include carcinogenesis, acute and late central nervous system risks, chronic and degenerative tissue risks, and acute radiation risks.[23] NASA scientists are working to understand the molecular, cellular and tissue mechanisms of damage, which include DNA damage processing, oxidative damage, cell loss through apoptosis or necrosis, changes in the extra-cellular matrix, cytokine activation, inflammation, changes in plasticity, and micro-lesions (clusters of damaged cells along heavy ion tracks). Knowing this information will help researchers develop the appropriate countermeasures.

How Do Scientists Study Biological Change During Spaceflight?

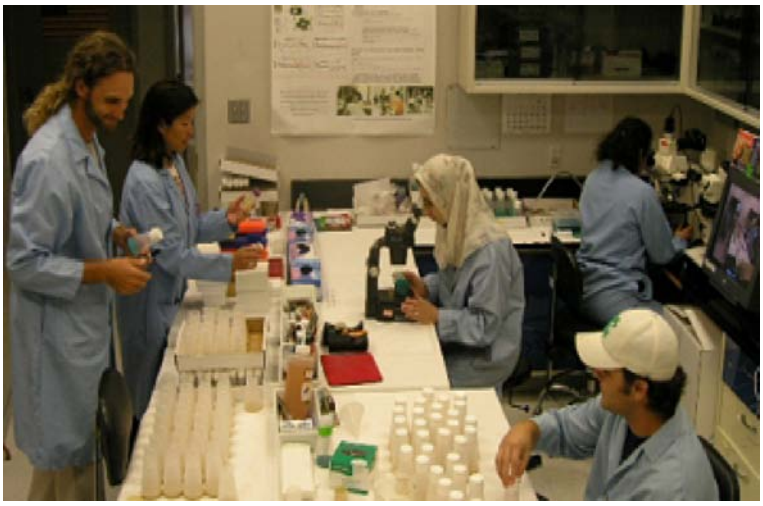

Figure 1: NASA Ames researchers in the Drosophila lab.

Because the radiation environment in space is different than that on Earth, the biological responses are different. As a result, NASA scientists must develop space biology experiments that are designed to carefully study model organisms in space. In this scenario, the organism is sent into space and allowed to grow and develop. This part of the experiment is called the flight experiment. The same experiment is also repeated on the Earth, and this is called a ground control, an example of which is shown in figure 1. Careful analysis of both the flight experiment and ground controls are critical to understanding the biological changes that result from spaceflight.

Many studies are also carried out in ground-based research. Opportunities to fly experiments can be rare, and experiments must be well planned. Ground-based research allows a variety of parameters to be tested so that the investigator can decide which will be the best to focus on in a spaceflight experiment. For radiation studies, ground-based research can also help in identifying the specific biological responses for a particular radiation source. This is because on Earth, biological experiments can be carried out using a source that simulates just one kind of radiation, rather than the complex mix of radiation types that make up the space radiation environment. With a better understanding of biological responses to space radiation, we will be able to better design our countermeasures.

Using Non-Human Organisms to Understand Radiation Damage

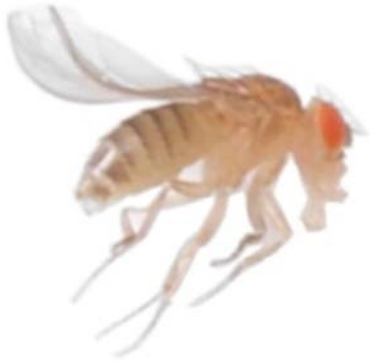

Figure 2: The fruit fly is a model organism.

To fully understand the biological response of radiation in humans, NASA scientists begin the process by studying model organisms. In general, biological systems are similar across many species; studying one animal can lead to deeper understandings of other

23 http://bioastroroadmap.nasa.gov/User/risk.jsp

animals, even humans. Some animals are easier to study than others, and those with short life cycles make it quicker to study multigenerational genetic effects. Another reason these organisms are commonly used is because scientists know a great deal about them. For most model organisms, their entire genome, physiological, and behavioral characteristics are well understood. Model organisms are small in size, so large numbers of them can be grown and studied in a small volume, which is very important for the confined environment aboard spacecraft. Having a large population to study also reduces the statistical variation and makes the research more accurate. Much of our understanding of life and human disease is because of scientists' work with model organisms. This is also true for what is known about the biological effects of space radiation. Examples of model organisms include bacteria, yeast, worms, plants, fruit flies, and many others. Fruit flies (fig.2), like humans, have reduced ability to learn when they are deprived of sleep. They can also sense the direction of gravity, and are affected by radiation. Moreover, they have many things in common with humans, including cellular processes, brain cell development, similar behaviors, and nearly identical disease genes. In fact, there is a great deal of similarity, or homology, between the DNA of these organisms and humans.

Other organisms like ordinary baker's yeast (Saccharomyces cerevisiae) also contain genes for DNA repair that are very similar to human genes with the same function. Therefore we can use yeast as a model system to explore the effects of radiation on cells. Like human cells, most yeast cells effectively repair DNA damage caused by UV radiation. However, some yeast strains have mutations that prevent them from performing certain types of DNA repair. Because they cannot repair all the DNA damage, these cells usually die after exposure to UV radiation. In addition to sensitivity to UV radiation, yeast is also sensitive to space radiation. In a biological assessment of space radiation in low-Earth orbit, yeast inside special experiment hardware has been shown to have a decreased rate of survival following exposure to beta particles (electrons) and low-energy protons.[24] Other findings suggest there are highly coordinated gene expression responses to gamma radiation. This knowledge is especially important when designing countermeasures for astronauts during long-term lunar surface operations or microgravity spacewalks.

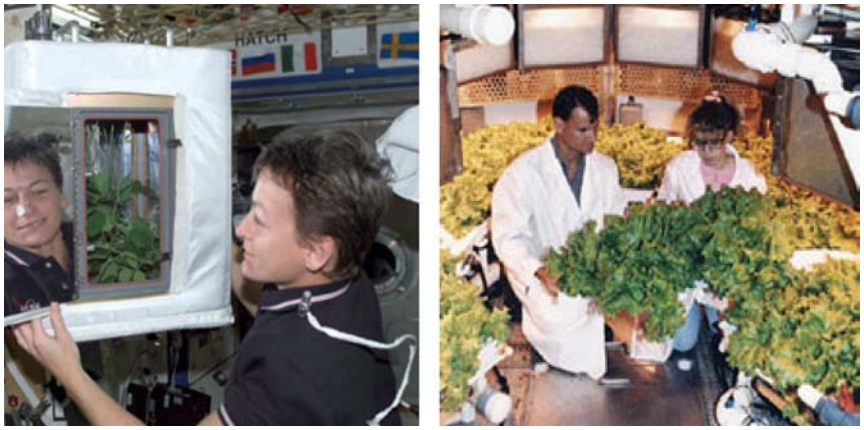

Figure 3: NASA scientists are looking for better ways to grow plants both on Earth and in space.

Plants are also commonly used in radiation studies. It has been shown that plant growth is inhibited by radiation. Like mammals, the embryo of a plant is very sensitive to radiation damage as compared to the adult. The rate of seed germination is reduced, and the rate of growth is slowed.[25] Excessive UV radiation will lead to an inhibition of plant growth processes in general. Such alterations in primary productivity (photosynthesis) can change entire ecosystems in the oceans, on land, and even in bioregenerative life support systems that would be aboard future spacecraft. Thus, NASA scientists must understand how plants respond to radiation if future space explorers depend upon the plants for nutrient cycling and food. Experiments involving plants in space, like the Biomass Production System, have been a favorite of astronauts during long-duration stays onboard the International Space Station (fig.3).[26]

24 http://mediaarchive.ksc.nasa.gov/detail.cfm?mediaid=5186
http://www.nasa.gov/images/content/58483main_Peggy_Whitson_Plants.jpg
25 www.esd.ornl.gov/programs/ecorisk/documents/tm13141.pdf
26 http://liftoff.msfc.nasa.gov/news/2003/news-plants.asp

What Are the Risks and Symptoms of Radiation Exposure for Humans?

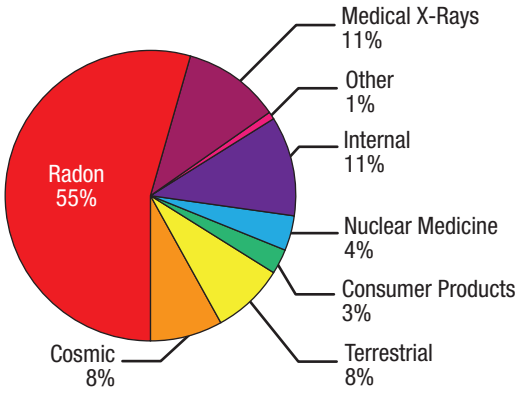

It is important to note that the biological effects of acute and chronic radiation exposure vary with the dose. An average background radiation dose received by an average person can be approximately 3 mSv/year (including radon) without causing detectable harm while an exposure of 1 Sv/hour can result in radiation poisoning (nausea, vomiting). Figure 4 shows causes of radiation exposure to the average population. A person exposed to 100 mSv has a roughly 1 in 200 chance of developing cancer later in life, while a 1,000 mSv dose will cause cancer in about 1 in 20 people. Receiving 3,000 to 5,000 mSv during a short period of time (minutes) results in death in 50% of the cases. A person that experiences a massive 10,000 mSv dose will risk death in a matter of just a few days or weeks. Both acute and chronic exposure to such large doses can cause bleeding and inflammation due to lowered platelet counts. Suppressed immune system function and infections are possible due to lowered white blood cell counts. Reduced fertility or permanent sterility could also result. In addition to causing damage at the tissue, organ, and whole organism level, radiation has the ability to destroy molecules like DNA.

Figure 4: Radioactive radon gas produced from the breakdown of uranium in the Earth's crust accounts for over half of the radiation exposure to the general public.
Image Credit: University of Illinois Extension.

What Is DNA?

DNA is the blueprint of life stored in the cells of every organism. DNA contains the code for all the information required for the synthesis of proteins, cell reproduction, and for organization of the tissues and organs. The information in the DNA is arranged in sections called genes. Gene codes are read by the cell's manufacturing system to make proteins. Proteins are the building blocks for biological structures and for the functional machinery of the body. Therefore it is vital to our health for the structure of DNA to remain intact.

What Is the Structure of DNA?

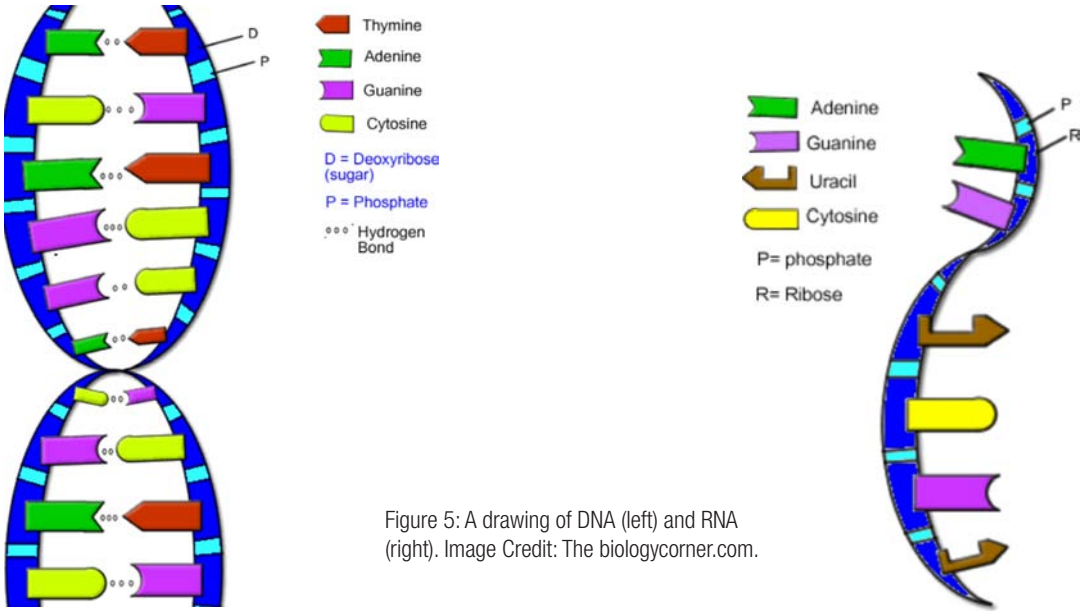

Figure 5: A drawing of DNA (left) and RNA (right). Image Credit: The biologycorner.com.

A DNA molecule (shown in fig. 5) has the shape of a double helix ladder that is only ≈2 nm wide. DNA is made of individual units called nucleotides. The information in DNA is coded in paired pyrimidine and purine nucleotides along an incredibly long molecule. A nucleotide contains three different types of molecules: a phosphate, a ribose sugar, and a base. The backbone of the helix is made of alternating phosphate and ribose sugar molecules. The rungs of the ladder are base pairs. Each ribose of the backbone has a base attached, which pairs with a base that extends from the opposite backbone. There are four different types of bases in DNA: adenine, thymine, guanine, and cytosine. DNA is arranged into 23 chromosomes in human cells. If stretched out, the DNA of one chromosome, on average, would be about 5 cm. If all DNA in a cell were lined end to end, the molecule would reach about 3 m. If you took all the DNA in all the cells from one human and lined it end to end, it would reach from the Earth to the sun 70 times.

What Is DNA's Role in Protein Production?

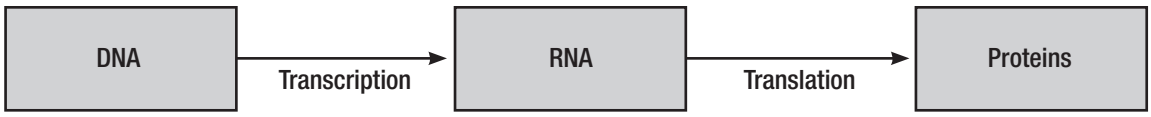

Figure 6: Protein production

DNA is the storage unit for the information used to make proteins. Before any protein manufacturing begins, the cell must transcribe DNA into another molecule. This other "messenger" molecule will carry only the code for the specific gene to a ribosome, which is the site of protein production. This messenger molecule is called ribonucleic acid (RNA). The ribosome reads the gene code of a messenger RNA and manufactures proteins by assembling long chains of amino acids together, one after another, in a process called translation. Each amino acid is coded for by a set of three nucleotides, or a codon, during translation of the RNA message, the RNA molecule sequence is read (translated) three consecutive nucleotides at a time. A protein typically consists of hundreds of amino acids that have been joined together. For example, imagine an RNA molecule that is 300 nucleotides long. That RNA molecule will be decoded by a ribosome, and the ribosome will construct a protein that is a chain of exactly 100 amino acids. A simplified chart summarizing protein production is shown in figure 6.

What Kinds of DNA Damage Occur Due to Radiation?

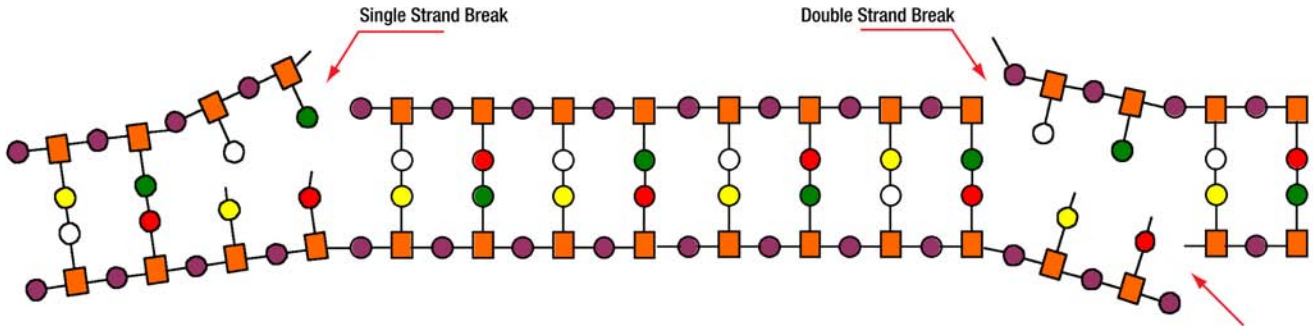

DNA is normally a long, continuous molecule that stores tremendous amounts of information vital for a cell to function normally. When a DNA molecule is broken, the long chain of information is fragmented and the original message to produce specific proteins is lost. When DNA is broken on one strand of the double helix, it is called a single strand break (SSB). If both strands of the DNA double helix are severed within 10 to 20 base pairs of each other, the break is called a double strand break (DSB). Figure 7 shows two examples of DNA damage. Other forms of damage that can occur include the loss of a base, and base modification such as oxidation. In many cases, cells are able to fix such breaks with repair systems that are specialized for different types of damage. The damage sites that remain can cause assembly of proteins to be stopped or started prematurely. If DNA replication occurs before the repair system finds the damage, there is a chance that a modified nucleotide is misread as a different nucleotide. In addition, sometimes the repair systems misread a damaged nucleotide and replace it with the wrong nucleotide. The result in both cases is a point mutation. A point mutation is a single change in the nucleotide sequence of a gene. This can alter the amino acid code, so that the protein produced from the gene has a different composition. Depending on where in the protein this occurs, the altered protein sequence can have no affect, or it can alter the protein and protein function substantially. The result may cause cellular or tissue abnormality. In more extreme cases, the presence of DNA damage that cannot be properly repaired can trigger apoptosis, or cell suicide (see the next section for information about apoptosis and radiation countermeasures). The individual cell is sacrificed to prevent greater damage to the whole organism.

Figure 7: DNA model with two examples of DNA damage shown. The parallel linked sequences of orange squares (□) and purple circles (○) represent the phosphate(○)-deoxyribose sugar (□) strands, or backbone, of a DNA molecule. The pairs of circles linking the two strands represent nucleotide base pairs. In the single strand break, note that although some nucleotide base pairs have been separated, only one strand of the two DNA strands has been broken (indicated by red arrow). In the more severely damaged double strand break example, nucleotide pairs have been split apart and both strands of the DNA molecule are broken (indicated by red arrows).

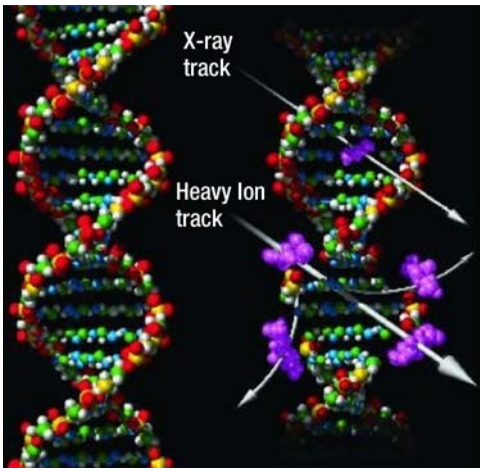

Figure 8: DNA before and after ionizing radiation. Image Credit: NASA

In some cases, the effects of radiation-induced DNA damage may not be readily or immediately observable. While some damage may not be severe enough to cause death to a cell or organism, its effects can become apparent several generations later. Figure 8 is a diagram of a normal DNA molecule before and after being hit by ionizing radiation.[27]

Damage to DNA can be caused directly or indirectly. As the ion travels through material, it will lose some of its energy to the molecules around it. Cosmic radiation contains heavy ions, which are the nuclei of atoms with atomic weights ranging from 14 (carbon) to 55 (iron) or greater. This means that the atom is missing anywhere from 14 to 55 or more electrons. As this particle moves through material, it will pull electrons from any source it can find. This ionizes the molecules along the path of the heavy ion. Protons, alpha particles, or larger fragments can be forcibly separated from the DNA. In addition, when the heavy ion moves through water, the hydroxide ions in water (OH-) can be ionized, losing an electron, to give hydroxyl free radicals (·OH). Such species have a strong propensity to restore the electron pair by pulling a hydrogen atom, complete with a single unpaired electron, from carbon-hydrogen bonds in sugars. One excellent source for this within cells is DNA. Nucleotide modifications or removal, SSBs, DSBs, or any combination of these can occur along or near the track of a heavy ion.

What Kind of Damage Can High Energy Ions Cause?

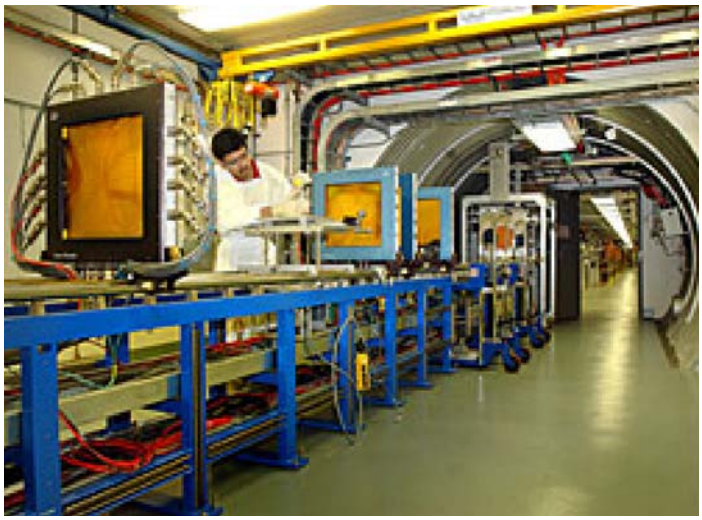

Figure 9: NASA Space Radiation Laboratory, at Brookhaven National Laboratory in Upton, New York.

Because of their high ionization density, heavy ions and HZE particles (high energy ions, discussed in the radiation background material) can cause clusters of damage where many molecular bonds are broken along their trajectory through the tissue. The cell's ability to repair DNA damage becomes impaired as the severity of clustering increases. These particles can also create damage along a long column of cells in tissue. In other words, cells will be damaged in streaks along the path of an HZE particle. Since HZE particles are rare on Earth, the prediction of biological risks to humans in space must rely on fundamental knowledge gathered from biological and medical research.[28]

Because spaceflight radiation biology experiments are extremely expensive and opportunities for flight are limited, NASA models spaceflight radiation exposure by studying organisms that have been exposed to radiation produced at special facilities here on Earth. Brookhaven National Labs (fig. 9)[29] and Lawrence Livermore National Laboratory[30] are two examples of facilities that have the ability to produce radiation that is similar to space radiation. This type of research greatly enhances our understanding of the biological response to space radiation, helps us to anticipate what may happen during future spaceflights, and develop countermeasures to help protect astronauts from radiation. For example, scientists have learned that mutations, chromosomal aberrations in plant seeds, development disturbances and malformations in small animal embryos, and even cell death in bacteria have resulted from the traverse of a single HZE particle.[31] Examples of cellular damage are shown in figure 10.

27 http://science.nasa.gov/headlines/y2004/17feb_radiation.htm
28 http://hrp.jsc.nasa.gov/?viewFile=program/srp
29 http://www.bnl.gov/medical/NASA/NSRL_description.asp
30 http://www.llnl.gov/
31 Acta Astronaut. 1994 Nov; 32(11):749-55.

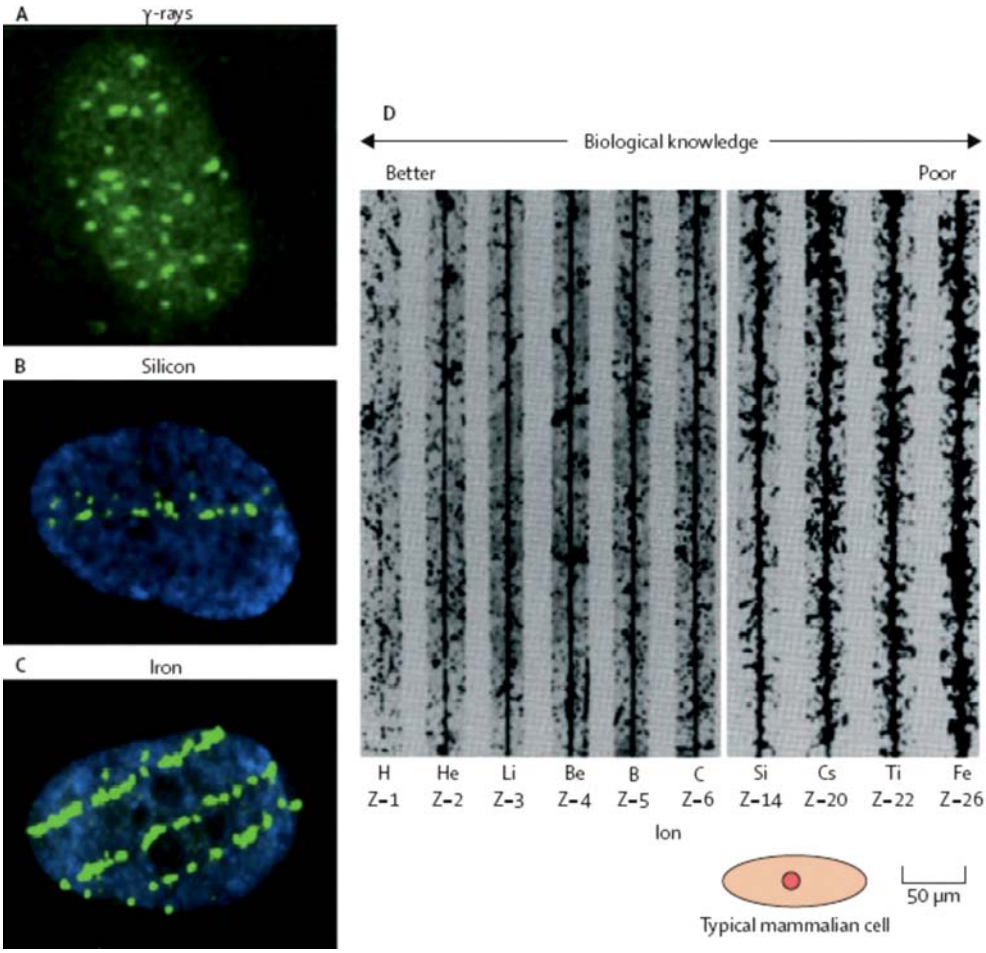

This diagram[32] shows a comparison of radiation damage in three human cell nuclei (above left). The nuclei were exposed to (A) gamma rays, (B) silicon ions, and (C) iron ions. Following exposure, the cells were stained so the scientists could observe where DNA damage occurred. Every green spot is a DSB. Notice that the gamma ray (electromagnetic waves) exposure in (A) produced uniform damage, whereas cells exposed to high-energy heavy ions show DNA damage along the path traveled by the ion. In (B) there is one track and in (C) there are three tracks. The damage tracks of ions with differing masses are seen in (D). Note that heavier ions cause a wider path of destruction. Our understanding of biological damage caused by heavy ions is very limited. A cell has been drawn to scale for comparison purposes. Image Credit: crater.bu.edu.

What Are the Consequences of DNA Damage?

If radiation changes the number or order of nucleotides (mutation) within a DNA molecule, the information that is stored within the DNA is altered. This can cause significant problems in cell structures and even in their function. Even if a DNA molecule has had only one nucleotide deleted, that error could be perpetuated when translated into RNA. In other words, when the RNA is produced, it will be made as if that missing nucleotide had never existed in the first place. Interestingly, the ribosome will not know the difference, because the cell assembles the RNA based on what it reads in the DNA. As a result, the ribosome will assume that the information in the RNA is correct (although we know that the nucleotide order in the gene has been shifted by one nucleotide). Protein synthesis carries on, the triplet codons are read by the ribosome, and amino acids are gathered and assembled into a protein structure that the DNA had not coded for originally. In this example, a malformed protein will be constructed that could have significant negative consequences. In summary, when the genotype (genetic information) of a cell is changed, the phenotype (the outward observable expression of the genetic information) may also be changed. Radiation is an environmental stimuli that has the ability to influence whether or not a gene turns on and off, for example, some cancer genes.

32 Cucinotta, F., Lancet Oncol 2006; 7: 431–35.

What Is the DNA Repair System?

The repair system is constantly monitoring our DNA to make sure it stays intact; proteins will congregate to sites of damage. So one way to measure DNA damage in tissues is by staining tissue samples to look for proteins involved in the repair system. This allows researchers to see where the damage occurred, and at how many sites. They can also monitor how fast the repair system takes to complete its job by staining the tissues at different times after radiation exposure. When possible, cells use the unmodified complementary strand of the DNA as a template to recover the original information. Without access to a template, cells use an error-prone recovery mechanism known as translesion synthesis as a last resort. Damage to DNA alters the three-dimensional configuration of the helix. These alterations can be detected by cellular repair mechanisms. Once damage is localized, specific DNA repair molecules move to the site. These molecules bind at or near the site of damage and induce other molecules to bind and form a complex that enables the actual repair to take place. The types of molecules involved and the mechanism of repair that assembles depend on the type of damage that has occurred and in what phase of the cell cycle that the cell is. Some examples of specific repair systems include: base excision repair (BER), which repairs damage due to a single nucleotide caused by oxidation, alkylation, hydrolysis, or deamination; nucleotide excision repair (NER), which repairs damage affecting longer strands of 2-30 bases. This process recognizes bulky, helix-distorting changes such as thymine dimers as well as SSBs; and mismatch repair (MMR), which corrects errors of DNA replication and recombination that result in mispaired nucleotides following DNA replication.

How Does UV Radiation Affect Us?

There are three kinds of UV radiation. UV-A radiation (wavelengths of 320-400 nm) plays a helpful and essential role in formation of Vitamin D by the skin. It is not absorbed by the ozone layer, and can cause sunburn and premature aging on human skin, immune system problems, and cataracts in the eyes. UV-B radiation (wavelengths of 290-320 nm), mostly impacts the surface of the skin. It is absorbed by DNA and the ozone layer, and is the primary cause of sunburn and skin cancer. After exposure to UV-B, the skin increases production of the pigment melanin. Melanin is skin pigment found in special skin cells called Melanocytes. These cells produce more melanin when exposed to UV in sunlight. The pigment absorbs the UV, preventing the UV from affecting other parts of cells and protecting your skin from UV damage. The third is UV-C, which is completely absorbed by the ozone layer and oxygen in the atmosphere.

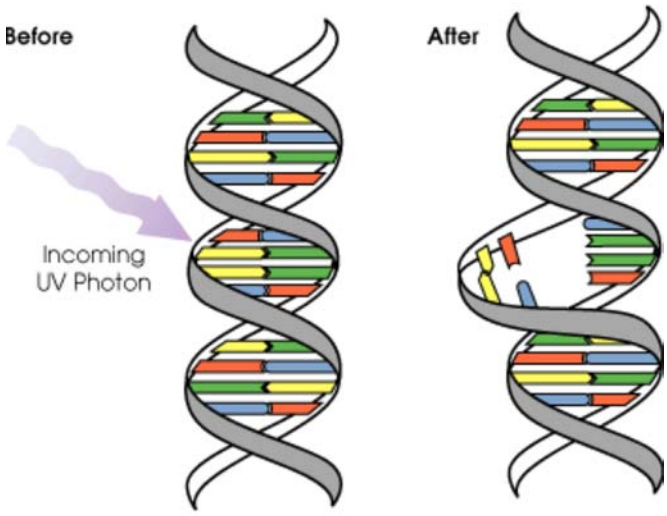

Figure 11: DNA readily absorbs UV-B radiation.

DNA readily absorbs UV-B radiation as shown in figure 11. In some cases, it causes the shape of the DNA to be changed. While cells are able to repair this damage through the use of specialized enzymes most of the time, sometimes damage is permanent and the irreparable damage has a cumulative effect that is perpetuated from then on as previously mentioned. UV damage can also cause a mutation, or change in the DNA of a gene. When this gene is transcribed and translated into a protein, the protein may contain an error that causes it be misshapen, function improperly, lead to cancer, or even cause cells to kill themselves.[33]

One in five Americans will develop skin cancer and one American dies from this disease every hour. People who have had several blistering sunburns before age 18 are at higher risk of developing melanoma, the most serious form of skin cancer. Individuals with fair skin and freckles have a higher risk of developing skin cancer, but dark-skinned individuals can also get this cancer. Regardless of your skin color, exposure to UV radiation can lead to premature aging of the skin, causing it to become thick, wrinkled, and leathery. Proteins in the lens of the eye can also be altered by radiation, leading to the formation of cataracts that can lead to partial or complete blindness. UV radiation may also suppress proper functioning of the body's immune system.

33 http://earthobservatory.nasa.gov/Library/UVB/

How Do Sunscreens Work?

Sunscreens act like a very thin shield by stopping the UV radiation before it can enter the skin and cause damage. Some sunscreens contain organic molecules (such as oxybenzone, homosalate, and PABA) that absorb UV-B and/or UV-A radiation. Others use inorganic pigments (such as titanium dioxide and zinc oxide or both) that absorb, scatter, and reflect both UV-A and UV-B light. Sunscreens are labeled with a Sun Protection Factor (SPF) rating that could also be thought of as a sunburn protection factor. For example, suppose that your skin begins to redden after 10 minutes in the sun. If you protected it with an SPF 15 sunscreen, it would take 15 times as long, or 2.5 hours, to get a comparable burn. Remember, SPF relates only to UVB protection; there is no standard measurement or rating for UV-A protection in the United States.

What Is Degenerative Tissue Damage?

As we have discussed, ionizing radiation alters DNA such that cell repair processes, cell cycle, or cell division are affected. Low numbers of SSB or DSB may provide a trigger for the gradual loss of cycling cells. Loss of repair mechanisms, or loss or reduction of cell division results in tissue degeneration. This can occur in almost all tissues, including the nervous system.

There are also radiation-induced bystander effects. These are biological responses in cells that are not themselves directly in the path of ionizing radiation or in a field of radiation. In fact, new studies show that an even larger portion of bystander cells, sometimes at considerable distance from the irradiated cells, can be affected. The radiation effects can be transmitted directly from cell to cell through channels (gap junctions) connecting cells. Alternatively, a directly hit cell can secrete factors, or signals, which travel out of the hit cell to neighboring cells. Bystander effects have been clearly established in cell culture systems, and a few studies are starting to provide evidence that bystander effects occur in vivo (the natural setting). Bystander effects amplify or exaggerate the action of even low dose radiation, so they can significantly increase radiation risk and tissue damage. This may be particularly important when ionizing radiation hits the nervous system, where bystander effects could lead to loss of sensory, motor, and cognitive functions.[34]

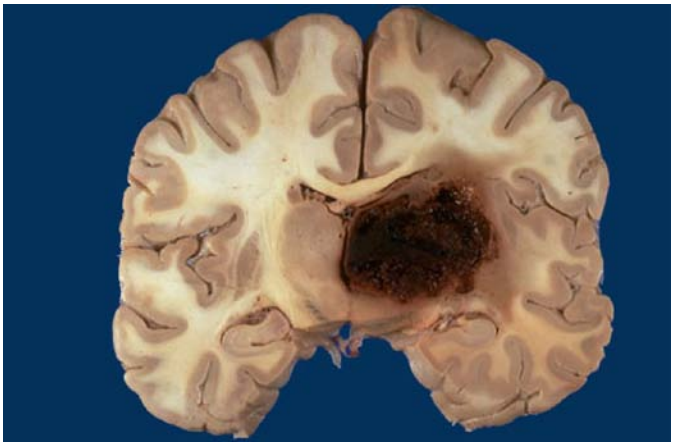

Figure 12: In this image, brain necrosis (unprogrammed cell death) has occurred. Similar damage could result from excessive radiation.

Degenerative tissue damage and central nervous system damage could be particularly dangerous if it occurs in the brain (see fig. 12) of astronauts. The damage could cause altered behavior. Since damage to the nervous system is not repairable, it could reduce the ability of astronauts to work and respond to their environment, especially in an emergency. It could eventually lead to loss of control over their entire body, or death.

34 Boyle, R., Radiation Biology Professional Development Course Charts, 2006.

Activity II: Modeling Radiation-Damaged DNA

In Activity II, students will use candy (or Styrofoam balls) to construct a model of deoxyribonucleic acid (DNA) and will then alter the model to visualize what happens to DNA when it is damaged by radiation.

You can customize this activity by instructing the students to either: (1) Construct a DNA model by first building individual nucleotides, and then assembling the double-stranded DNA molecule (page 4; this more accurately represents the natural biochemical process of DNA assembly), or (2) Construct the entire DNA model exactly as shown in the activity (page 5).

Background

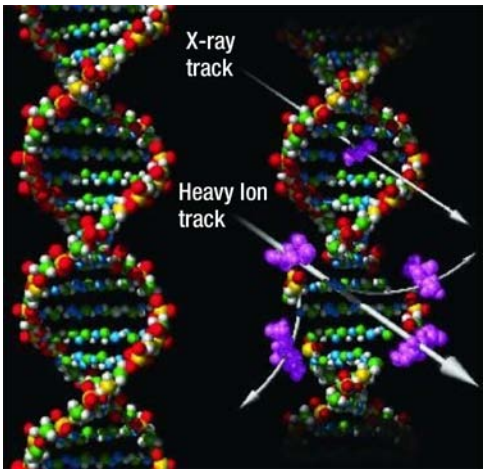

Figure 13: Molecular model depicting normal DNA (left) and radiation damaged DNA (right). Image Credit: NASA

DNA is the blueprint of life stored in the cells of every organism. A DNA molecule has the shape of a double helix ladder that is only ≈2 nm wide. DNA is made of individual units called nucleotides. Each nucleotide has two parts – a phosphate-sugar part that forms part of the backbone, or strand, and the base that is the information for the sequence, or, genetic code. The backbone strands of the helix are made of alternating phosphate and ribose sugar molecules. The bases match up along the center of the ladder to join the two strands together. The base pairs form the "rungs" of the DNA ladder. There are just four different types of bases in DNA: adenine, thymine, guanine, and cytosine. Figure 13 shows computer-generated molecular models of normal DNA, and DNA that is experiencing damage due to incoming radiation. Breaks in the two strands that form the backbone of DNA are among the most difficult for cells to repair. Radiation can sever one or both strands of the molecule, forming single or double strand breaks. Figure 14 is a diagram showing the difference between the two forms of damage on an DNA molecule. In this activity, students will start by building 4-base-pair models of a DNA molecule, and then they will join together in groups of four to combine the 4-base-pair models together and create a 16-base-pair DNA model. Refer to Modules 1 and 2 for background information about radiation and biological effects of radiation exposure.

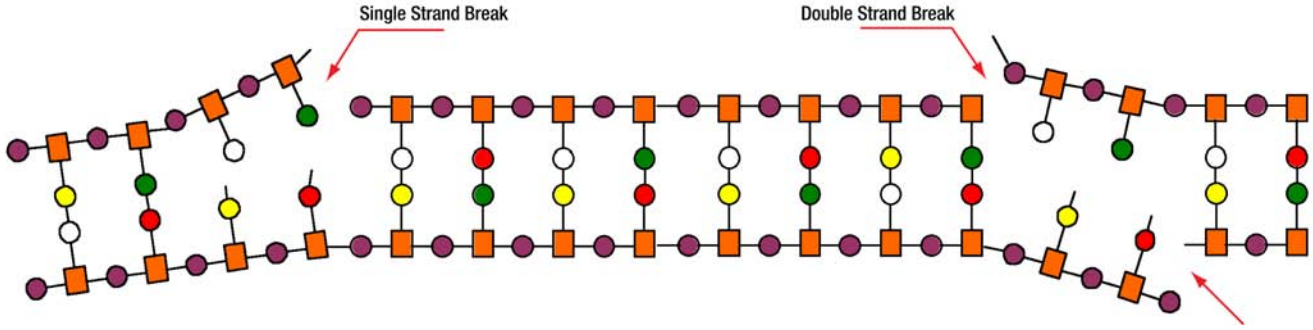

Figure 14. DNA model with two examples of DNA damage shown. The parallel linked sequences of orange squares (□) and purple circles (○) represent the phosphate(○)-deoxyribose sugar (□) strands, or backbone, of a DNA molecule. The pairs of circles linking the two strands represent nucleotide base pairs. In the single strand break, note that although some nucleotide base pairs have been separated, only one strand of the two DNA strands has been broken (indicated by red arrow). In the more severely damaged double strand break example, nucleotide pairs have been split apart and both strands of the DNA molecule are broken (indicated by red arrows).

Objectives:

By the end of this lesson, the students will be able to:

- Construct a model of a DNA molecule.
- Understand that DNA can be damaged from radiation.
- Visualize models of different kinds of radiation-damaged DNA.
- Explain the difference between double strand and single strand breaks.

Research Question:

Why is a double strand break in DNA more damaging than a single strand break?

Discussion Questions:

For planning a human-tended lunar outpost, have students discuss in detail how the presence of space radiation will affect the design of habitats for humans and other living organisms (such as crops grown for food). Other possible topics for discussion include:

- How many strands make up DNA?
- What does DNA do?
- What is a single strand break?
- What is a double strand break?
- Can DNA function when it is broken?
- What do the toothpicks in this activity represent?
- What kinds of radiation can damage DNA?

National Education Standards[35]:

Unifying Concepts and Processes
    Systems, order and organization
    Evidence, models, and explanation
Science in Personal and Social Perspectives
    Natural hazards
    Personal health

35 National Science Education Standards, Center for Science, Mathematics, and Engineering Education (CSMEE), National Academy of Sciences, National Academy Press, Washington, DC., 1996, ISBN 0-309-05326-9.

Science and technology in society
Physical Science
Transfer of Energy
Earth and Space Science
Structure of the Earth system

Materials:

1. Gum drops, five colors minimum (As an alternative, marshmallows could be used).
2. Candy orange slices, (or other soft candy that is larger than gum drops).
3. Plain flat toothpicks (may be cut in half).
4. Option: One inch-diameter Styrofoam balls can be substituted for candy. The balls can be colored or labeled by the students to represent the bases, phosphates and sugars. There should be a minimum of 6 different colored items.
5. Colored pencils
6. 4 – 5 Paper towels each, or a large piece of paper, to provide working space
7. Large table (or space on floor) to place long DNA models

Provide each student with the candies (or Styrofoam balls) and toothpicks needed to construct a DNA molecule that is four base pairs in length. Define the key for your models below.

Number of candies for each DNA Model: (fill in color)
8 = (P)_____ = Phosphate group
8 = (Sugar) _____ = Deoxyribose sugar group
2 = (C)_____ = Cytosine base
2 = (G)_____ = Guanine base
2 = (T)_____ = Thymine base
2 = (A)_____ = Adenine base

30 = (lines) Toothpicks = chemical bonds

After each student has constructed their model, partner four students together and combine all four models to create one 16-base-pair long DNA model.

Time allotment: 60 - 120 minutes

References:

Additional three-dimensional DNA modeling can be done using kits that are available commercially from science education material suppliers.

Going Further:

For additional research opportunities, have students investigate:

- Astrobiology and Radiation (to understand the effect of radiation on the surface of Mars and implications for life on Mars).
- Beneficial uses of radiation, such as radiation therapy, nuclear imaging in medicine (CT Scans or PET Scans),
- Brachytherapy, or the use of radioactive material in smoke detectors.

Name: _____ **Date:**_____

Constructing A DNA Model One Nucleotide At A Time

Directions: Use the instructions and diagrams below to help construct your model of DNA. The model that you will create will be made from eight nucleotides. The nucleotides will be assembled together to create a DNA model that is four complimentary nucleotide pairs in length - the completed model will look like a ladder. After filling in the color key to distinguish each component in the DNA model, use toothpicks to connect the candies together as shown in the diagram below. Each toothpick represents the chemical bonds that hold the building blocks of DNA together.

1. Working on a clean surface, group candies by color. Determine which color will represent each DNA component and fill in the key. Then color or write in the color name in the diagram below showing the P, Sugar, C, G, A, and T.

Key for DNA Model (fill color in blank):
(P) = Phosphate group = _____
(Sugar) = Deoxyribose sugar group = _____
(C) = Cytosine base = _____
(G) = Guanine base = _____
(T) = Thymine base = _____
(A) = Adenine base = _____

(lines) Toothpicks = chemical bonds

2.

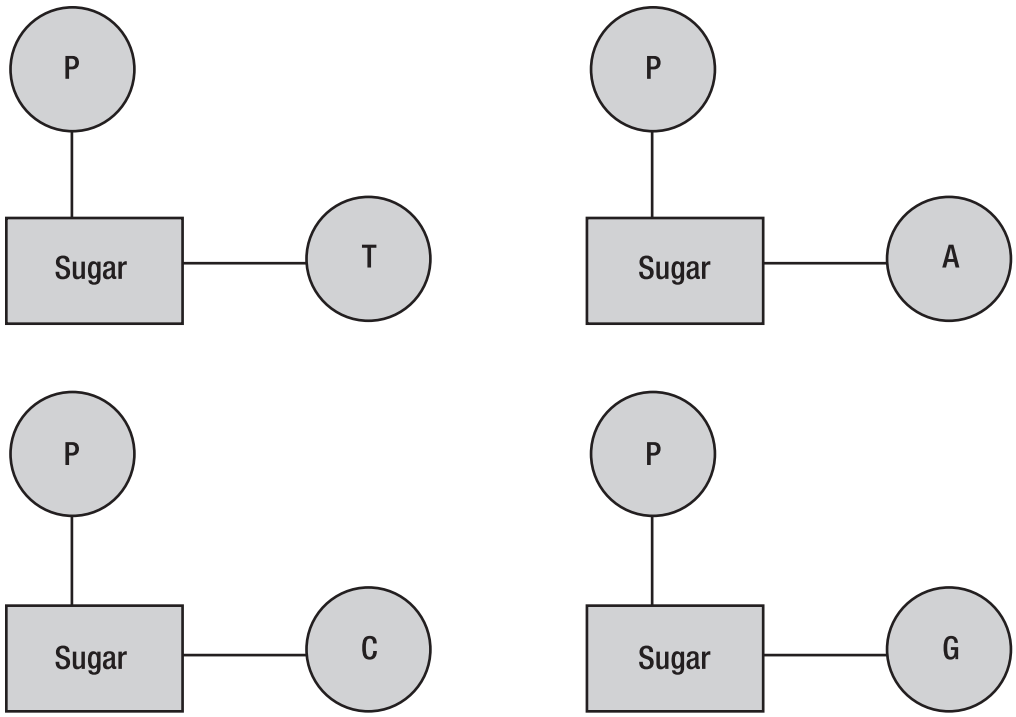

Construct the four nucleotides as shown in the diagram below.

3. To construct the first strand of DNA, place each nucleotide laying flat on the table in front of you. Use a toothpick to connect the sugar of one nucleotide with the phosphate of another. Repeat this step until all four nucleotides are connected. When this is complete, one strand of your DNA molecule is finished.

4. Construct four more nucleotides identical to those you just constructed.

5. Connect the correct complimentary base to your first nucleotide to form the first base pairing in the DNA "ladder". Remember: in DNA, adenine only bonds with thymine (A:T or T:A), and cytosine only bonds with guanine (C:G or G:C), and the phosphate group links the deoxyribose sugars to form the backbone. If you need help, use the diagram in the discussion sheet.

6. Continue adding the remaining nucleotides to form your DNA model. When all eight nucleotides are in place, you have completed your double-stranded model of DNA.

7. Follow the instructions and answer the questions on the "Modeling Radiation Damaged DNA Discussion Sheet."

Name: _____ **Date:**_____

Constructing A DNA Model

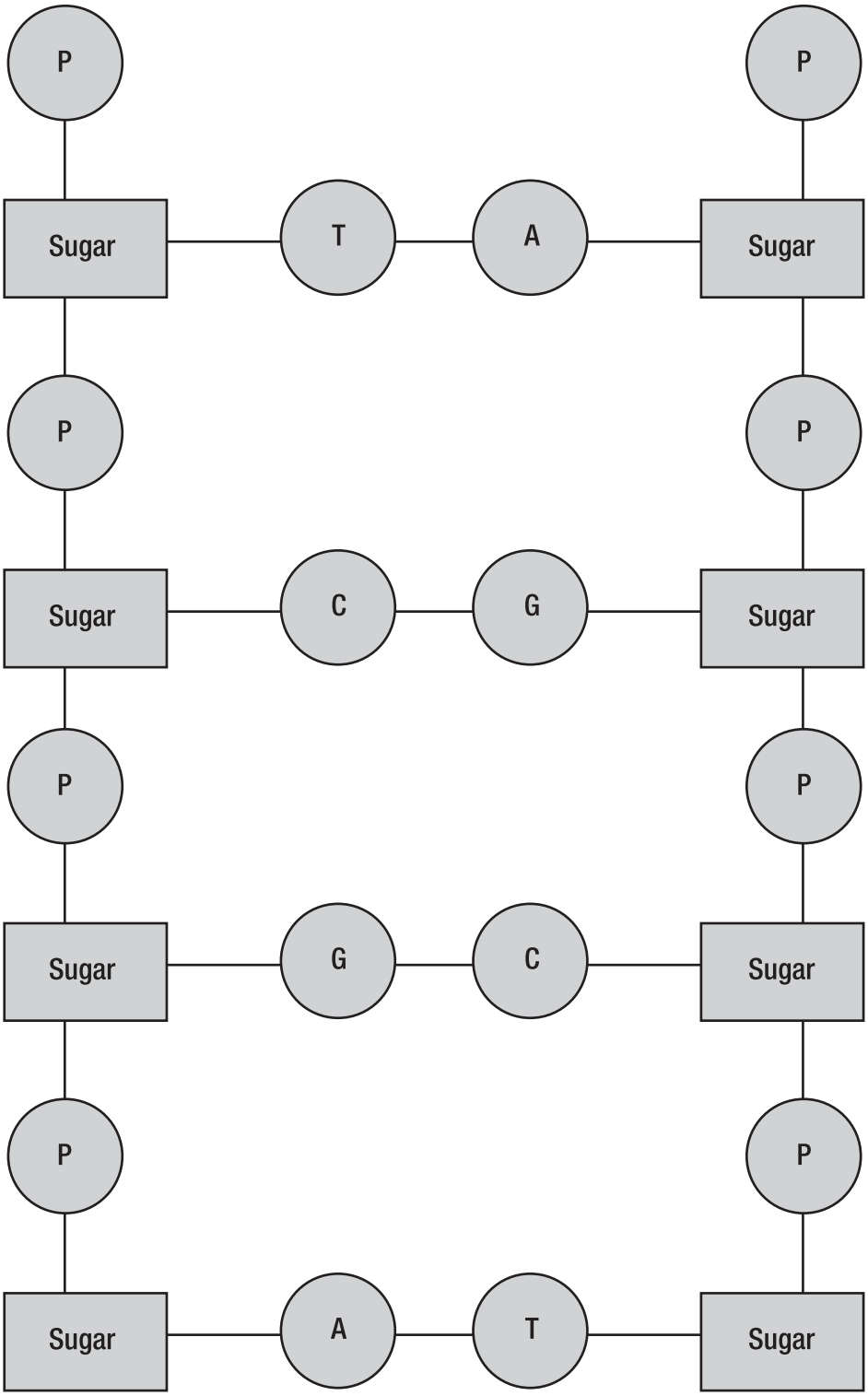

Directions: Use the diagram below to help construct your model of DNA. This will vary depending upon your model components. The color key identifies each component of the DNA model. Use toothpicks to connect the candies (or Styrofoam balls) together. The toothpick connections represent the chemical bonds that hold the building blocks of the DNA molecule together. After follow the instructions and building your DNA molecule, answer the questions on the "Modeling Radiation-Damaged DNA Discussion Sheet."

Name: _____ **Date:**_____

Modeling Radiation Damaged DNA Discussion Sheet

(1) How many strands of nucleotides make up DNA?

(2)

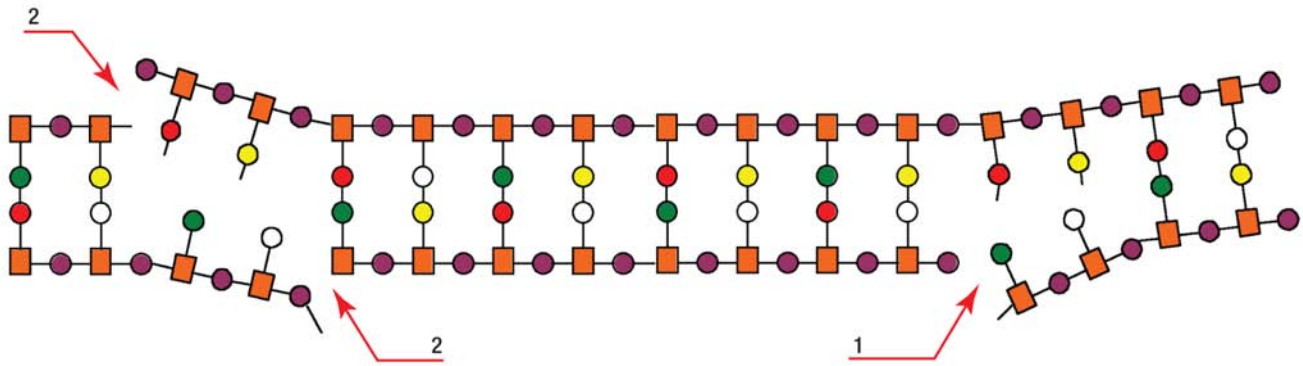

Study the diagram below. Partner up with three other students and combine your models to make a longer DNA model. Imagine that your DNA molecule is being bombarded by radiation. Modify your DNA model to look similar to the break labeled "1." Answer the following questions:

How many nucleotide strands of your DNA model have been broken? _____

What do the toothpicks represent? _____

Is your DNA model in one or two pieces? _____

Is this a single or double strand break? _____

(3) Imagine that even more radiation bombards your DNA molecule. Modify your DNA model to look similar to the break labeled "2." Answer the following questions:

How many nucleotide strands of your DNA model have been broken? _____

Is your DNA model in one or two pieces? _____

Is this a single or double strand break? _____

(4) Which chemical bonds must be repaired in a double strand break to return the molecule back to its original shape?

(5) Can DNA function normally if it is broken?

(6) What effect would a few single strand breaks would have on a cell? On the body?

(7) What effect would many double strand breaks would have on a cell? On the body?

(8) What kinds of radiation can damage DNA?

Answer Key Modeling Radiation Damaged DNA Discussion Sheet

(1) How many strands of nucleotides make up DNA?

two

(2)

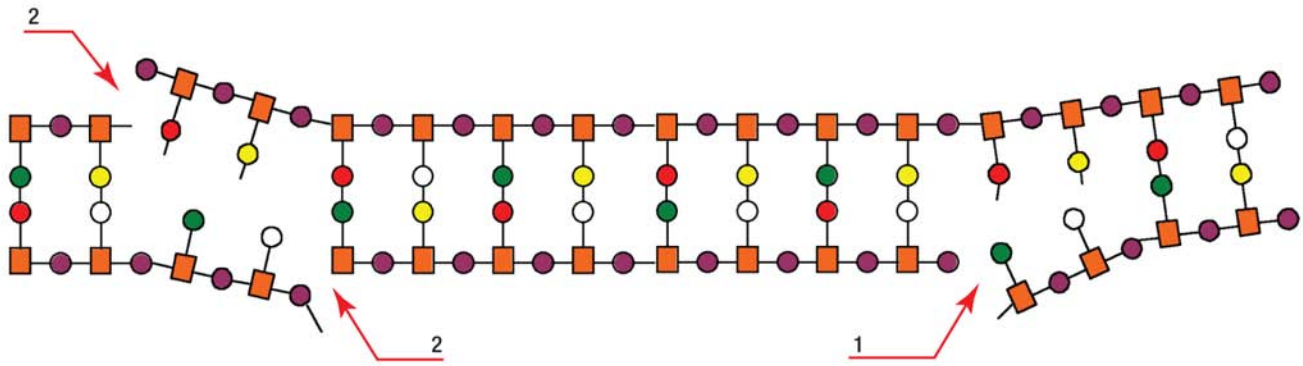

Study the diagram below. Partner up with three other students and combine your models to make a longer DNA model. Imagine that your DNA molecule is being bombarded by radiation. Modify your DNA model to look similar to the break labeled "1." Answer the following questions:

How many nucleotide strands of your DNA model have been broken? one

What do the toothpicks represent? chemical bonds that hold the building blocks of the DNA molecule together

Is your DNA model in one or two pieces? one

Is this a single or double strand break? single strand break

(3) Imagine that even more radiation bombards your DNA molecule. Modify your DNA model to look similar to the break labeled "2." Answer the following questions:

How many nucleotide strands of your DNA model have been broken? two

Is your DNA model in one or two pieces? two

Is this a single or double strand break? double strand break

(4) Which chemical bonds must be repaired in a double strand break to return the molecule back to its original shape?

The bonds between the phosphates and sugars on both DNA strands, and those between the nucleotides must be repaired.

(5) Can DNA function normally if it is broken?

No, not until it is repaired.

(6) What effect would a few single strand breaks would have on a cell? On the body?

Cells with DNA containing a few sites of single stranded damage are likely to be able to repair the damage. However, some of repair may be done incorrectly. Incorrectly repaired DNA can result in mutations within the genetic code. Dependingon the region of DNA where a mutation takes place, the result may have no physiological consequence, or it may cause minor or major changes in how a cell functions. One or more mutations can reduce the ability of a cell to control cell division. If this happens, the exposed person may develop cancer. These effects may take years to decades to become apparent.

(7) What effect would many double strand breaks would have on a cell? On the body?

Many double strand breaks would badly damage DNA. This would be difficult for a cell to repair. Cells that contain DNA that is badly damaged may not be able to repair the damage, and the cells die. If this occurs in only a few cells, this is actually better for the organism, because there is then no chance of mutations resulting from faulty repair of the DNA. However, if DNA is badly damaged in many cells in a particular tissue or organ, and a large number of cells die, then that tissue or organ no longer can function properly. This can compromise the exposed person's health, within weeks, or over time, up to years.

(8) What kinds of radiation can damage DNA?

High energy, ionizing radiation such as X-rays and gamma rays, and particle radiation such as galactic cosmic radiation.

Protection from Radiation

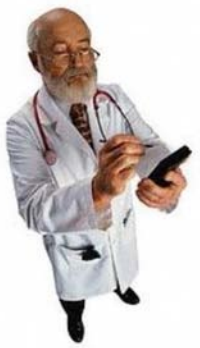

Space radiation can penetrate habitats, spacecraft, equipment, spacesuits, and can harm astronauts. Minimizing the physiological changes caused by space radiation exposure is one of the biggest challenges in keeping astronauts fit and healthy as they travel through the solar system. As mentioned previously, ionizing radiation is a serious problem that can cause damage to all parts of the body including the central nervous system, skin, gastrointestinal tract, skeletal system, and the blood forming organs. However, biological damage due to radiation can be mitigated through implementation of countermeasures that are designed to reduce radiation exposure and its effects. In this section, we will discuss the use of radiation dosimetry and operational, engineering, and dietary countermeasures.

Why is NASA Studying Radiation Countermeasures?

Radiation protection is essential for humans to live and work safely in space. To accomplish this challenging task, NASA has developed the Radiation Health Program. The goal of the program is to carry out the human exploration and development of space without exceeding acceptable risk from exposure to ionizing radiation. Legal, moral, and practical considerations require that NASA limit risks incurred by humans living and working in space to acceptable levels.[36] To determine acceptable levels of risk for astronauts, NASA follows the standard radiation protection practices recommended by the U.S. National Academy of Sciences Space Science Board and the U.S. National Council on Radiation Protection and Measurements.[37]

What is Radiation Dosimetry?

In low Earth orbit, astronauts lose the natural shielding from solar and cosmic radiation provided by the Earth's atmosphere. In deep space astronauts also lose the shielding provided by the Earth's strong magnetic field. So, to achieve the goal of the NASA Radiation Health Program, it is necessary to monitor the radiation environment inside and outside a manned spacecraft.

An important part of every manned mission is radiation dosimetry, which is the process of monitoring, characterizing, and quantifying the radiation environment where astronauts live and work. Radiation biology support during missions also includes: calculated estimates of crew exposure during extra-vehicular activity; evaluation of any radiation-producing equipment carried on the spacecraft; and comprehensive computer modeling of crew exposure. Space station crewmembers routinely wear physical dosimeters to measure their accumulated exposure and, post flight, provide a blood sample to measure radiation damage to chromosomes in blood cells.[38] In addition, experiments on the Space Station have been carried out using a synthetic human torso, which has over 300 strategically placed dosimeters to determine the levels of cosmic radiation absorbed by specific organs in the human body during space flight.[39] Active monitoring of space radiation levels within the Space Station is achieved with dosimeters both to identify the best-shielded locations within the Space Station and to give early warning should radiation levels increase during a mission due to solar storms.

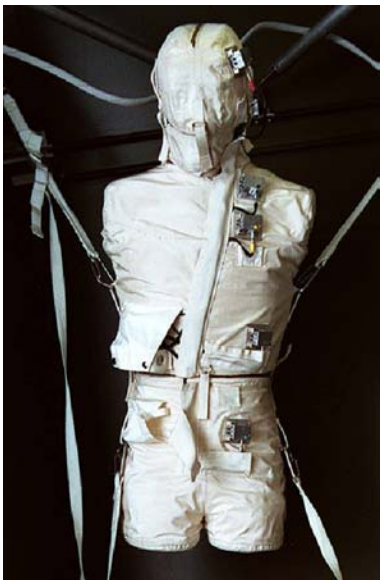

NASA uses an anatomical model of a human torso and head that contains more than 300 radiation sensors.

All these sources of information are carefully analyzed before, during, and after to help mission planners mitigate the four significant radiation-related health risks that are described in the NASA Bioastronautics Critical Path Roadmap:[40] cancer, radiation damage to the central nervous system, chronic and degenerative tissue diseases, and acute radiation sickness. See the previous section for information on the biological effects of radiation.

36 http://srag.jsc.nasa.gov/Index.cfm#
37 http://www.nasa.gov/audience/foreducators/postsecondary/features/F_Understanding_Space_Radiation_prt.htm
38 http://exploration.nasa.gov/programs/station/Chromosome-2.html
39 http://exploration.nasa.gov/programs/station/Torso.html
40 http://bioastroroadmap.nasa.gov/User/risk.jsp

What Are Operational Countermeasures?

Currently, the main operational countermeasure against the adverse affects of radiation is simply limiting astronaut exposure, which means limiting the amount of time astronauts are allowed to be in space. This is accomplished primarily by shortening overall mission duration on the Space Station to 3-6 months, reducing the time astronauts spend outside of the spacecraft during spacewalks, and planning space missions during times of reduced solar storm activity. However, since future long-term missions of exploration to the Moon and beyond will both take longer (a round-trip to Mars will last at least two years) and expose astronauts to a more damaging types of radiation, other strategies such as better shielding and mitigation strategies are necessary before astronauts can spend extended periods in deep space.

What Are Engineering Countermeasures?

Engineering countermeasures are structures or tools that are designed to shield astronauts from radiation. Depending on where astronauts are living and working, the radiation shielding requirements will vary because of exposure to different types and levels of radiation. The most penetrating ionizing radiation (gamma rays and galactic cosmic rays) can pass through aluminum but is stopped by thick and dense material such as cement. In general, the best shields will be able to block a spectrum of radiation. Aboard the space station, the use of hydrogen-rich shielding such as polyethylene in the most frequently occupied locations, such as the sleeping quarters and the galley, has reduced the crew's exposure to space radiation. Since the Space Shuttle and the International Space Station are in low Earth orbit, where the quantity and energy of the radiation is lower and the Earth's atmosphere provides protection, these spacecraft require less shielding than a base on the surface of the Moon. On the Moon, radiation shields would need to be very thick to prevent the primary cosmic rays (high-energy protons and heavy ions) from penetrating into habitation modules where astronauts will live. Such shielding could include the metal shell of a spacecraft or habitation module, an insulating layer of lunar water, or both.

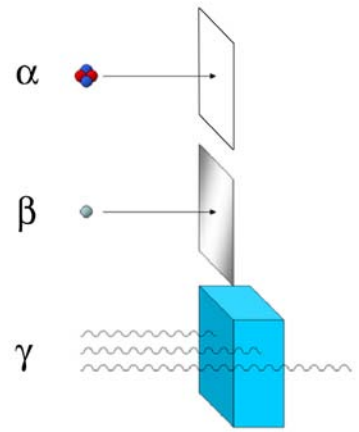

The composition and thickness of a material affects its ability to shield radiation.

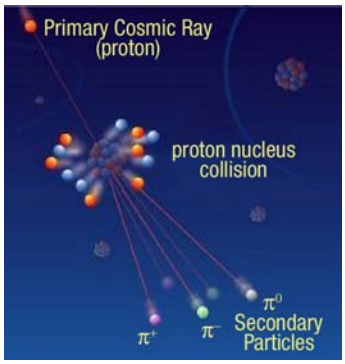

Collisions between high-energy radiation and shielding can produce damaging secondary particles.

Problems with shields arise when space radiation particles interact with the atoms of the shield itself. These interactions lead to production of nuclear byproducts called secondaries (neutrons and other particles). If the shield isn't thick enough to contain them, the secondaries that enter the spacecraft can be worse for astronauts' health than the primary space radiation. Surprisingly, heavier elements such as lead produce more secondary radiation than lighter elements such as carbon and hydrogen. Consequently, a great deal of research has been performed on a lightweight polyethylene plastic, called RFX1, which is composed entirely of lightweight carbon and hydrogen atoms.[41] Research shows that polyethylene is 50% better at shielding solar flares and is 15% better at shielding galactic cosmic radiation as compared to aluminum. Water is another hydrogen-rich molecule that can absorb radiation. However, the oxygen content in water makes it a lot heavier than polyethylene, and therefore is much more expensive to launch. Generally, lighter shields can greatly reduce the harmful effects of incoming space radiation particles, but they cannot completely stop them.

NASA scientists have also investigated the development of electrostatic radiation shields,[42] which generate positive and negative electric charges that deflect incoming electrically charged space radiation. Another method of radiation protection that has been proposed is to use the lunar regolith (the pulverized dusty material on the Moon's surface) to shield a human colony.

41 http://science.nasa.gov/headlines/y2005/25aug_plasticspaceships.htm
42 http://www.nasa.gov/centers/goddard/news/topstory/2004/0930grb.html

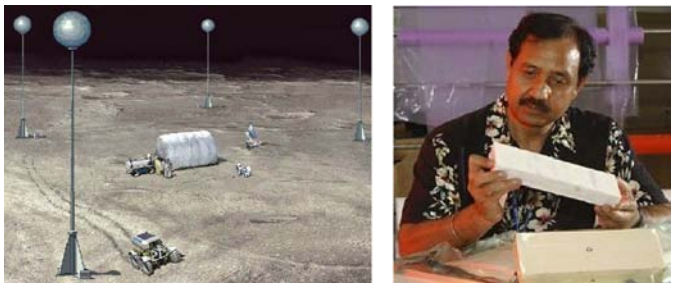

NASA has investigated electrostatic and plastic shielding. Combinations of different engineering, operational, and dietary countermeasuers help improve radiation protection. Image Credit: NASA Goddard Space Flight Center.

Although existing shielding can solve some radiation concerns, it makes spacecraft heavy and expensive to launch. Moreover, it does not provide complete protection against radiation. Shields five to seven centimeters thick can only block 30 to 35 percent of the radiation, which means that astronauts could still be exposed to up to 70 percent of the radiation that passes through the shields.[43] For this reason, NASA is also investigating the use of medical and dietary supplements to mitigate the effects of ionizing radiation.

What are Dietary Countermeasures?

Dietary countermeasures are drugs, that when ingested by an astronaut, may have the potential to reduce effects of ionizing radiation. These supplements can be broadly categorized into two groups. The first group includes specific nutrients that prevent the radiation damage. For example, antioxidants like vitamins C and A may help by soaking up radiation-produced free-radicals before they can do any harm. Research has also suggested that pectin fiber from fruits and vegetables, and omega-3-rich fish oils may be beneficial countermeasures to damage from long-term radiation exposure. Other studies have shown that diets rich in strawberries, blueberries, kale and spinach prevent neurological damage due to radiation. In addition, drugs such as Radiogardase (also known as Prussian blue) that contain Ferric (III) hexacyanoferrate (II) are designed to increase the rate at which radioactive substances like cesium-137 or thallium are eliminated from the body.[44]

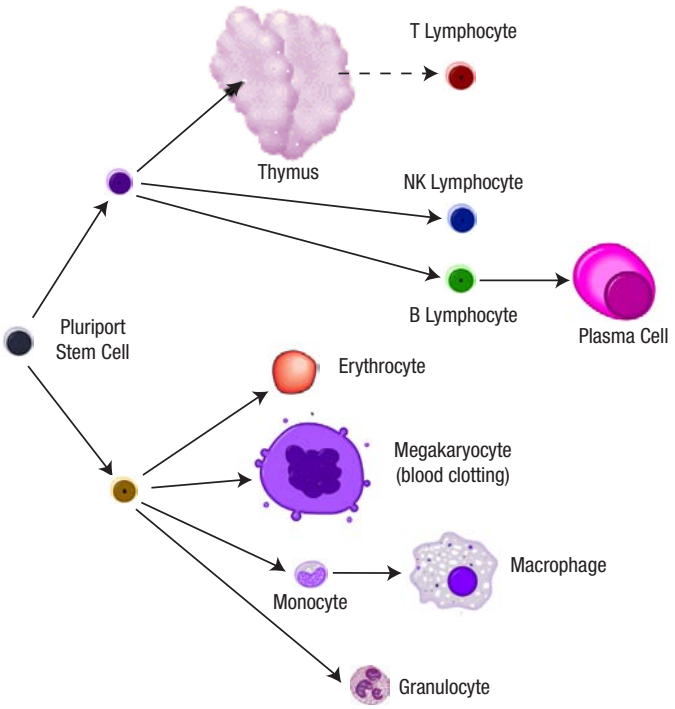

Stem cells in the bone marrow produce a wide range of blood cell types. Image Credit: Stem Cell World.

The second group of dietary agents currently being considered for protection against ionizing radiation includes drugs that can facilitate faster recovery from radiation damage. These dietary agents offer protection by stimulating the growth of surviving stem and progenitor cells, or by lengthening the duration of the cell cycle segment that checks for and repairs damaged genes.[45] Although these types of drugs (radioprotectants) are now used to treat people exposed to radiation contamination on Earth, they may be good candidates for use on long duration space missions. It is important to note, however, that when administered in effective concentrations, some radioprotectants also have limiting negative side effects such as nausea, hypotension, weakness, and fatigue.

One natural defense system is for an abnormal radiation damaged cell to self-destruct before the cell becomes cancerous; this is achieved by activation of the cell's apoptosis gene (programmed cell death). Apoptosis can also be triggered intentionally by exposing the cell to enzymes or specific ligands that bind to a cell's death receptors. Other approaches that may also be useful aim to enhance the DNA repair system and immunoresponse by facilitating faster recovery of cell populations damaged by radiation. There are several such pharmaceuticals now in clinical trials. Some drugs, for example, stimulate the immune system to "restore and repopulate" bone marrow cells after radiation exposure. Other drugs appear to reduce gene mutations resulting from radiation exposure.

43 http://www.nasa.gov/vision/space/travelinginspace/keeping_astronauts_healthy_prt.htm
44 http://www.fda.gov/bbs/topics/NEWS/2003/NEW00950.html
45 http://www.nasa.gov/vision/space/travelinginspace/keeping_astronauts_healthy_prt.htm

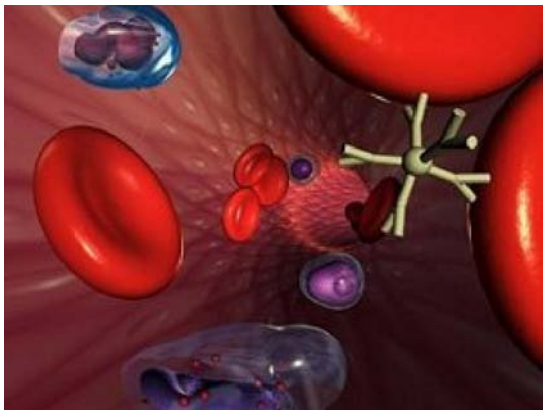

Dietary countermeasures have effects at the molecular level. Image Credit: NASA.

Radiation protectants originally developed to protect military personnel in the event of nuclear warfare are now being used to protect cancer patients against the harmful effects of radiation treatment. Although large doses of ionizing radiation are damaging, small amounts are required for some biological processes. For example, vitamin D, necessary for maintenance and growth of bones, is normally produced in a person's skin through exposure to ultraviolet light. Since the Space Station is shielded to keep out harmful amounts of ultraviolet radiation, normal vitamin D production in an astronaut's skin is inhibited. To compensate, the astronauts will require vitamin D supplements.[46]

46 http://www.nasa.gov/vision/space/travelinginspace/keeping_astronauts_healthy_prt.htm

Activity III: Space Weather Forecasting

In Activity III, students will investigate solar activity by plotting sun spot data (from 1945 to present) and by interpreting images of the sun. The students will use the data to predict the best time for future long duration human spaceflight missions to Mars.

The data can be graphed by hand on graph paper or with a computer. Alternatively, you can provide them the graph found at the end of this activity.

Background

To help students understand space weather and how it influences spaceflight mission planning, we can use the analogy of traveling by car during winter months here on Earth. For example, if you knew that cold weather or even a blizzard were possible during a trip, you would prepare for such conditions by packing a winter survival kit, blankets, warm clothing, food, and other gear necessary to survive in the storm in the event something would go wrong. However, if you were able to read a weather forecast before embarking on your trip, you might find that you could leave a few days early or a few days later to avoid the cold, blizzard-like conditions entirely. Like a winter weather forecast, we can use space weather forecasts to help plan for spaceflight missions and reduce dangers and problems associated with radiation while exploring space.

The Solar Cycle

For hundreds of years, scientists have been studying the Sun and have noticed that it has an 11-year cycle of sunspot activity.[47] During "solar maximum," the Sun is very active, has a large number of sunspots, and effectively shields the inner solar system from most galactic cosmic rays (GCRs).[48] During "solar minimum," the Sun is relatively inactive, has a low number of sunspots, and subsequently allows GCRs to reach the inner solar system in greater numbers. The dose from GCRs is approximately 2.5 times higher at solar minimum than at solar maximum.[49]

It is also important to note that some solar activity that affects the radiation environment of the solar system cannot be predicted with the same accuracy as sunspots. In addition to electromagnetic radiation, the Sun sometimes emits huge streams of particle radiation during events called Coronal Mass Ejections (CMEs). A CME is when the sun sprays a fountain of plasma that consists mainly of electrons, protons, and other elements like helium, oxygen, and iron away from the solar surface. CMEs vary in size; they can be much larger than the Earth. Coronal Mass Ejections occur more frequently during solar maximum, and can be harmful to astronauts. Particle radiation from a Coronal Mass Ejection can travel at varying speeds. The average speeds are about 424 km/s, and will reach the Earth or the Earth's Moon in about 98 hours, or Mars in 150 hours (assuming that Mars is 228,000,000 km away from the Sun).[50]

CMEs are a particularly high risk event for astronauts because of our inability to predict them. They occur about once every month during solar maximum and once every eight months during solar minimum. During a trip to Mars, it is highly likely that astronauts might encounter three or more CMEs, and probably more while on the surface of Mars, depending upon the duration of their stay.[51] It has been estimated that if a major CME occurred while astronauts were on the Moon, their skin could receive an acute radiation dose up to 6 Sv, with bone marrow doses close to 0.9 Sv, which might cause some health problems (see the health effects from acute radiation exposure in Activity 2).

In summary, the information we know and gather about sunspots allows scientists to predict when the sun will be most active and when it will be least active, which in turn allows us to determine when the radiation environment of the solar system will be potentially less harmful for astronaut explorers. We can develop space weather forecasts that can be used to help in planning when

47 http://sohowww.nascom.nasa.gov/classroom/classroom.html
48 GCRs are a form of very high-energy particle radiation that come from outside the solar system and can be damaging to spacecraft and astronauts. For more information on GCRs, see Module 1 and 2 of the Radiation Biology Educator Guide.
49 http://image.gsfc.nasa.gov/poetry/workbook/p72.html
50 http://sohowww.nascom.nasa.gov/classroom/notsofaq.html#CME_SPEED
51 http://image.gsfc.nasa.gov/poetry/workbook/p74.html

a mission should take place. The forecast can also be used to identify periods of time when astronauts and sensitive electronics or hardware might need more protection from harmful blasts of solar radiation.

Objectives:

By the end of this lesson, the students will be able to:

- Identify sunspots in images of the Sun.
- Plot sunspot number versus time on a graph (this chart could be provided to students if they are unable to plot the data).
- Understand a graph of sunspot data.
- Understand that scientists have observed sunspots for hundreds of years.
- Describe how the number of sunspots on the Sun changes over time.
- Describe how solar activity can be used in spaceflight mission planning.
- Explain why protecting people and astronauts from radiation is important.

Research Question:

In what years will the next solar maximum and solar minimum occur, and which is best for astronaut travel?

Discussion Questions:

Have students discuss in detail how solar weather influences the distance astronauts could travel away from the protective shelter of a lunar outpost. Other possible topics for discussion include:

- When is the next solar maximum? The next solar minimum?
- Why must astronauts be shielded from radiation?
- How can solar activity data be used in space weather forecasting?
- What is the duration of the solar cycle?
- How long does it take a Coronal Mass Ejection to reach Earth? Mars?

National Education Standards[52]:

Unifying Concepts and Processes
    Evidence, models, and explanation
    Change, constancy, and measurement
    Form and function
Science as Inquiry
    Abilities necessary to do scientific inquiry
    Understandings about scientific inquiry
Physical Science
    Properties and changes of properties in matter
Life Science
    Diversity and adaptations of organisms
Earth and Space Science
    Earth in the solar system
Science in Personal and Social Perspectives
    Risks and Benefits
    Natural Hazards

52 National Science Education Standards, Center for Science, Mathematics, and Engineering Education (CSMEE), National Academy of Sciences, National Academy Press, Washington, DC., 1996, ISBN 0-309-05326-9.

Materials:

After describing to the students the difference between solar maximum and solar minimum, provide the students the Sunspot Data Set, the Sunspot Worksheet, and the Space Weather Forecasting Worksheet, the glossary, and the following materials:

1. Graph paper
2. Colored pencils (red and green, other colors may also be used)
3. Optional: Computer with graphing capability
4. Optional: the completed graph of sunspot activity

Time allotment: 60-90 minutes

References:

http://www.spaceweather.com/
http://sohowww.nascom.nasa.gov/
http://science.msfc.nasa.gov/ssl/pad/solar/images/zurich.gif

Going Further:

For additional research opportunities, have students investigate:

- Solar activity
- The SOHO spacecraft
- Space weather on the Moon and Mars
- The Maunder Minimum
- The history of sunspot observations

Sunspot Data Set

Directions: Use this data set to graph the number of sunspots that occurred from 1945 to 2005.[53] Plot the year on the x-axis and the number of sunspots on the y-axis using the Plotting Sunspots on a Graph Worksheet or a computer. Connect the dots to see the trends in sunspots. Answer the questions on the Space Weather Forecasting Worksheet and Sunspot Worksheet.

Sunspots Per Year			
Year	Number of Sunspots (average)	Year	Number of Sunspots (average)
1945	32	1976	12
1946	100	1977	26
1947	171	1978	87
1948	167	1979	146
1949	174	1980	149
1950	104	1981	147
1951	64	1982	115
1952	31	1983	65
1953	13	1984	44
1954	3	1985	16
1955	35	1986	11
1956	126	1987	29
1957	168	1988	101
1958	172	1989	162
1959	145	1990	145
1960	102	1991	144
1961	45	1992	94
1962	30	1993	55
1963	22	1994	31
1964	7	1995	18
1965	12	1996	8
1966	39	1997	20
1967	86	1998	62
1968	98	1999	96
1969	105	2000	123
1970	107	2001	123
1971	67	2002	109
1972	67	2003	66
1973	37	2004	43
1974	32	2005	30
1975	14	2006	15

53 ftp://ftp.ngdc.noaa.gov/STP/SOLAR_DATA/SUNSPOT_NUMBERS/AMERICAN_NUMBERS/YEARLY This data has been rounded to the nearest whole number. An observer computes a daily sunspot number by multiplying the number of groups he/she sees by ten and then adding this product to his total count of individual spots. Results, however, vary greatly, since the measurement strongly depends on observer interpretation and experience and on the stability of the Earth's atmosphere above the observing site. Moreover, the use of Earth as a platform from which to record these numbers contributes to their variability, too, because the sun rotates and the evolving spot groups are distributed unevenly across solar longitudes. To compensate for these limitations, each daily international number is computed as a weighted average of measurements made from a network of cooperating observatories.

Name: _____ **Date:**_____

Sunspot Worksheet

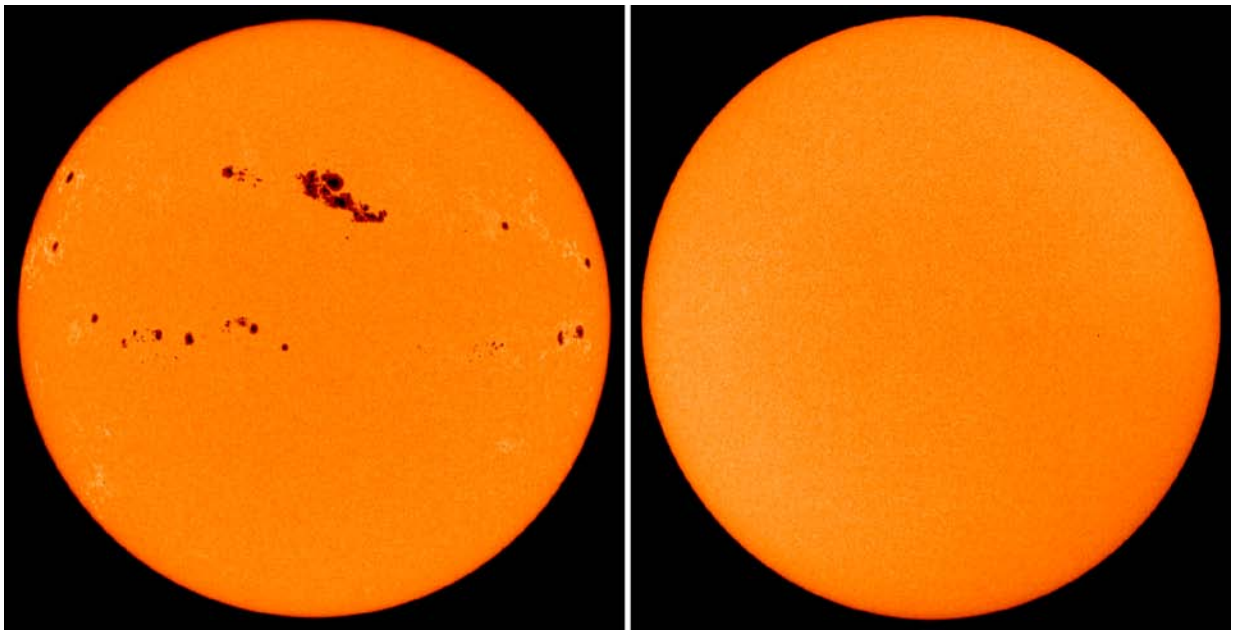

Directions: Answer the questions by studying the images of the sun.

Image Credit: NASA Solar and Heliospheric Observatory (SOHO).

(1) Observe the two images of the sun. Describe how the images differ.

(2) How many sunspots can you count in the left image? _____

(3) How many sunspots are in the right image? _____

(4) In which picture does the sun seem more active? Why?

(5) Which solar condition would you predict is better for reducing Galactic Cosmic Radiation exposure to astronauts during long duration space travel?

Name: _____ **Date:**_____

Space Weather Forecasting Worksheet

Directions: Answer the following questions by using your graph of sun spot data and the sunspot worksheet.

(1) In what year did the most number of sunspots occur? _____

(2) In what year did the least number of sunspots occur? _____

(3) On average, how many years are between the peak sunspot activity? _____
(This period of time is known as the solar cycle).

(4) Does the sun vary in its activity? _____ Why?

(5) Where might the left image from page 1 of the worksheet be located on this graph? Mark the position the graph with a green "O".

(6) Where might the right image from page 1 of the worksheet be located on this graph? Mark the position on the graph with a red "X."

(7) Approximately what year will be the next solar maximum? _____

Will this be a good travel time for astronauts?_____ Why or why not?

(8) Approximately what year will be the next solar minimum? _____

Will this be a good travel time for astronauts? _____ Why or why not?

(9) If you were a space tourist, when would you want to fly into space? Why? What part of the solar cycle was the Sun in when you were born?

Answer Key Sunspot Worksheet

Directions: Answer the questions by studying the images of the sun.

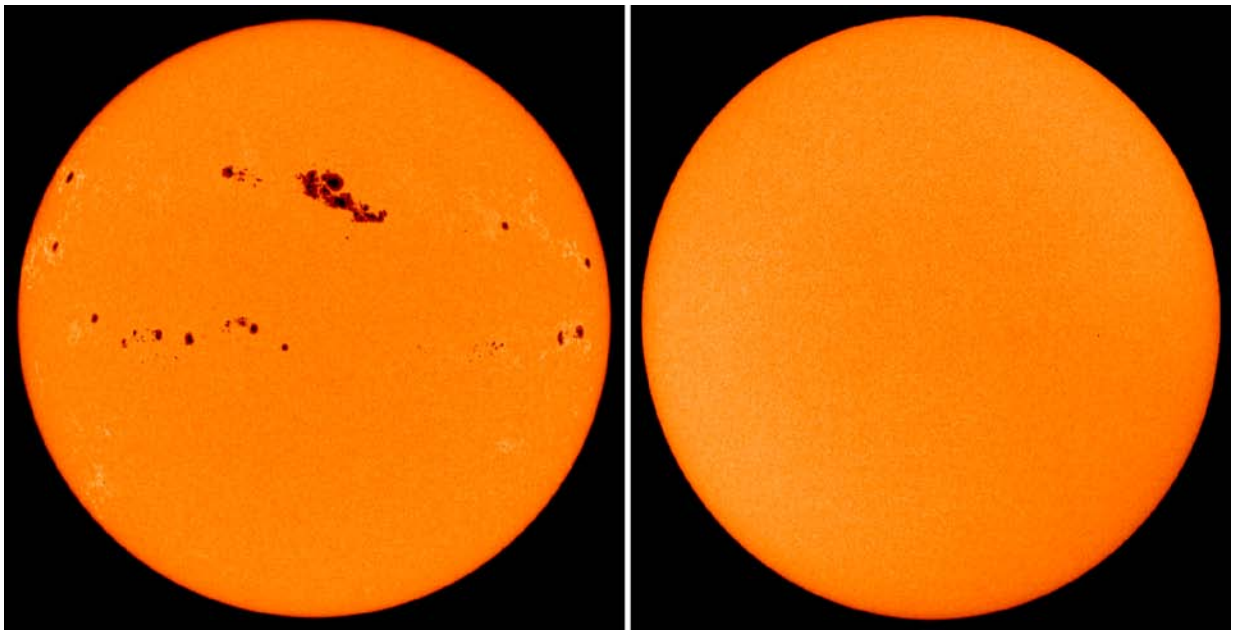

Image Credit: NASA Solar and Heliospheric Observatory (SOHO).

(1) Observe the two images of the sun. Describe how the images differ.

The image on the left has many more sunspots than the image on the right. Some of the sunspots are huge while others are small. There are no sunspots on the right image.

(2) How many sunspots can you count in the left image?

there are approximately 20 individual spots and 3 or 4 very large clusters of sunspots

(3) How many sunspots are in the right image?

none

(4) In which picture does the sun seem more active? Why?

The left image – there are more sunspots on the sun.

(5) Which solar condition would you predict is better for reducing Galactic Cosmic Radiation exposure to astronauts during long duration space travel?

For better shielding from Galactic Cosmic Radiation (GCR), the image on the left. A large number of sunspots corresponds to more solar activity; because the sun is able to better shield the solar system from harmful GCR during active periods, space travel during periods of more solar activity might be better to reduce GCR exposure. However, coronal mass ejections (CME) will be more common, and will pose radiation risks to astronauts. Traveling during years when the Sun's activity is similar to the image on the right would help space explorers avoid CME associated with solar maximum.

Answer Key Space Weather Forecasting

Directions: Answer the following questions by using your graph of sun spot data and the sunspot worksheet.

(1) In what year did the most number of sunspots occur?

1949

(2) In what year did the least number of sunspots occur?

1954

(3) On average, how many years are between the peak sunspot activity? (This period of time is known as the solar cycle).

11 years

(4) Does the sun vary in its activity? Explain.

yes-changes in solar activity are caused by changes in its magnetic field

(5) Where might the left image from page 1 of the worksheet be located on this graph? Mark the position the graph with a green "O".

Students could put a green "O" at a solar maximum, or a year of high sunspots, such as in 2001, 2000, 1990, 1989, 1981, 1980, 1970, 1969, etc.

(6) Where might the right image from page 1 of the worksheet be located on this graph? Mark the position on the graph with a red "X."

Students could put a red "X" at a solar minimum, or a year of low sunspots, such as in 2006, 1996, 1986, 1976, 1964, etc.

(7) Approximately what year will be the next solar maximum?

2011

Will this be a good travel time for astronauts? Answers will vary Why or why not?

A large number of sunspots corresponds to more solar activity. Because the sun is able to better shield the solar system from harmful GCR during highly active periods, space travel during solar maximum might be better. Astronauts would potentially be exposed to less GCR radiation, but will likely be exposed to the radiation dangers associated with CME and solar flares, events that are common during solar maximum.

(8) Approximately what year will be the next solar minimum?

2017

Will this be a good travel time for astronauts? Answers will vary Why or why not?

Few to no sunspots corresponds to little solar activity. Because the sun is less able to shield the solar system from harmful GCR during less active periods, space travel for astronauts during solar minimum might be more dangerous because they could potentially be exposed to much more harmful GCR. However there will be less CMEs and solar flares, so the particle radiation coming from the Sun will be less.

(9) If you were a space tourist, when would you want to fly into space? Why? What part of the solar cycle was the Sun in when you were born?

Student answers will vary – but presumably students would want to travel during periods of low radiation. Students will refer to their chart to determine solar activity during the year they were born.

Name: _____ **Date:**_____

Plotting Sunspots on a Graph Worksheet

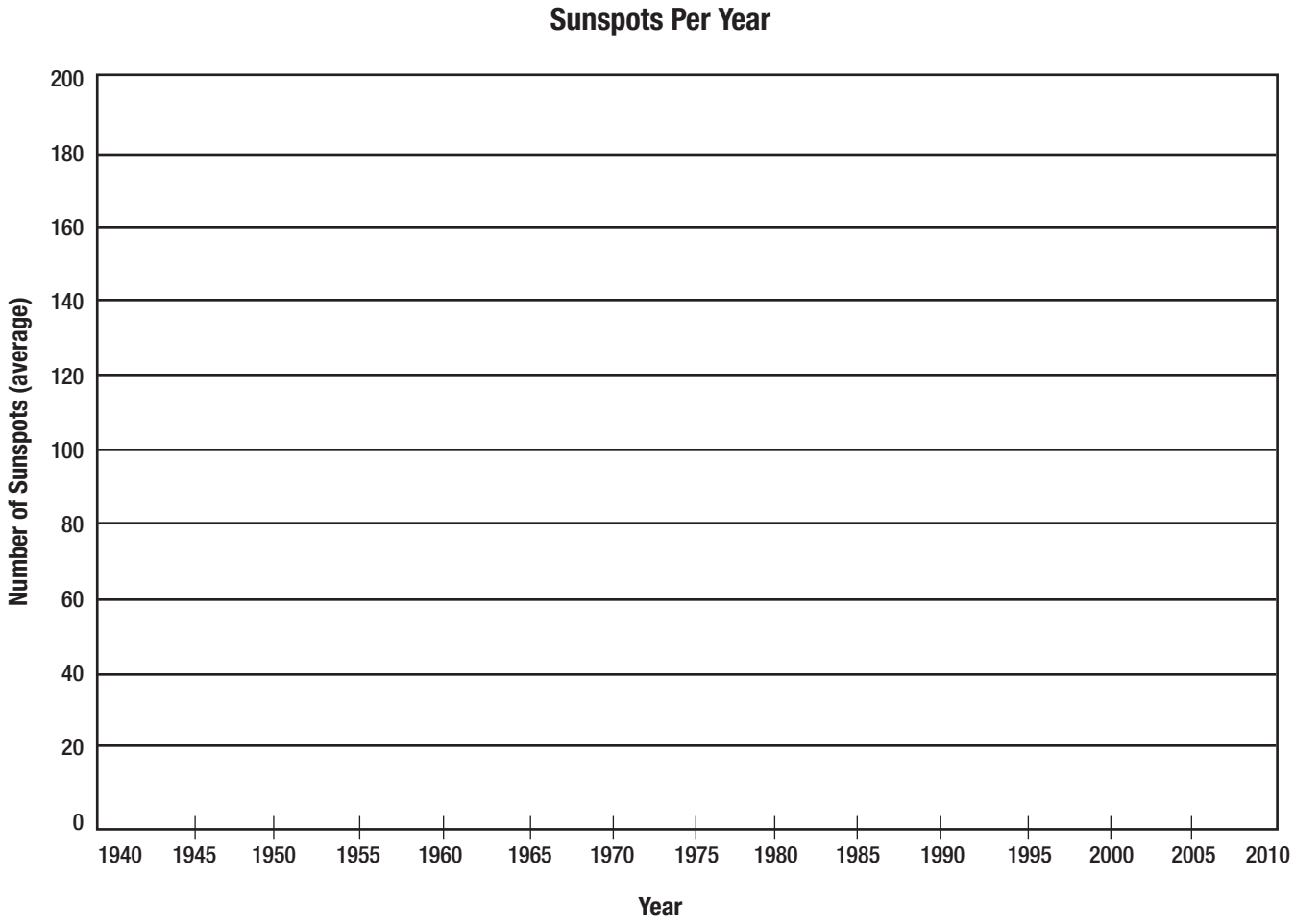

Answer Key **Plotting Sunspots on a Graph Worksheet**

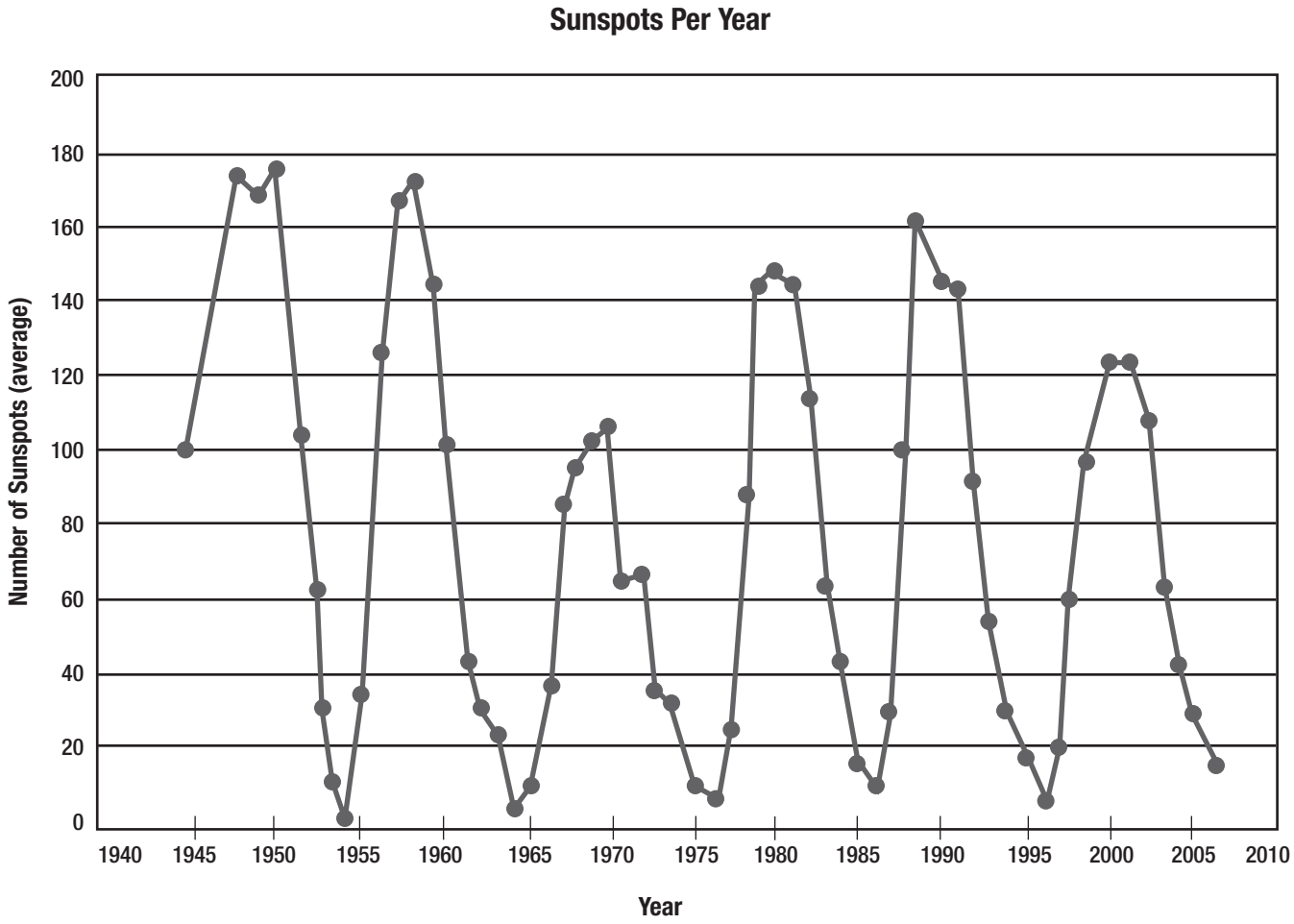

Applications to Life on Earth: Radiation as a Tool

Now that we have an understanding of radiation, its biological effects, and radiation countermeasures, it is important to learn about the beneficial uses of radiation. In this section, we will discuss examples of how ionizing radiation is used at clinics and hospitals to diagnose disease and injury, and summarize several radiation and radioactive isotope applications.

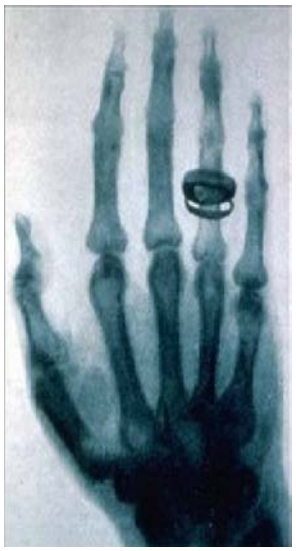

Figure 1: An early X-ray image.

The Discovery of X-rays

Wilhelm Conrad Röntgen is chiefly associated with his discovery of X-rays. In 1895, Röntgen was carrying out experiments with a cathode ray electron generator (a sealed glass vacuum tube). He shielded the glowing tube with thick cardboard and was surprised to notice that sensitized paper at some distance from the tube would still glow–evidently as a result of radiation from the generator. Röntgen placed his hand between the generator and the coated paper on the wall and was astonished to observe that the shadow of the bones in his hand had projected on the paper as well! He repeated this experiment and created a "röntgenogram" of his wife's hand–the first ever X-ray image on film. For this work, Röntgen was awarded the first Nobel Prize in Physics in 1901. To this day, radiographs (X-ray images of a patient's body) are essential tools in the treatment of disease and injury.

Fluoroscopy

For certain kinds of health conditions, simple radiographs may not be sufficient. When real time observation or medical interventions are required, fluoroscopy is commonly used. Although it exposes a patient to a much higher dose of radiation than a conventional X-ray, fluoroscopy allows a doctor to observe an X-ray image of a patient's body in real time. This technique enables doctors to observe surgical procedures like an angioplasty, heart by-pass grafting, and coronary angiography (an X-ray examination of chambers, blood vessels, and blood flow in the heart). It also allows for real-time study of gastrointestinal processes.

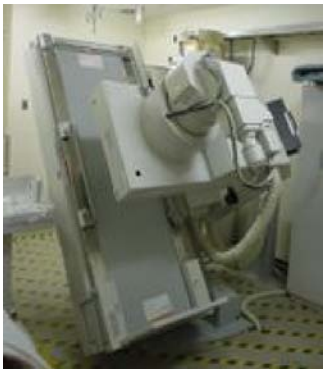

Figure 2: A fluoroscope.

CT Scanners

Another technique that is based on X-rays technology is computed axial tomography, also known as CT or CAT Scan. Interestingly, the data imaging techniques previously used on the spacecraft Mariner 4, which flew by Mars in 1964, eventually lead to medical applications in CAT scans, diagnostic radiography, brain and cardiac angiography and ultrasound technologies.[54] CT scanners use X-ray equipment to gather X-ray images from different angles around the body in spirals or slices. Computers are then used to assemble the images for a three-dimensional visualization of the patient's internal anatomy. The dose received during one CT Scan is approximately the same as 2-3 chest x-rays equivalents. The same image processing technology has evolved and is used for applications like crop forecasting, planetary surface characterization, mapmaking, water evaluation, and disaster management.

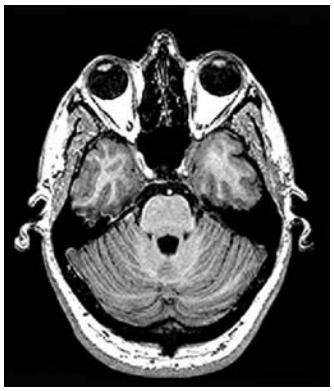

Figure 3: A CAT Scan image of a human head.

Nuclear Medicine

Since the discovery of X-rays, scientists and doctors have worked together to develop tools that allow for imaging of internal anatomy and soft tissues. In nuclear medicine, doctors a variety of imaging tools with radioactive substances to image a patient's internal anatomy and function. This is accomplished by introducing radioactive elements (radioisotopes) into the body of a patient by injection, inhalation, ingestion, or topical application. Different radioisotopes then preferentially concentrate in certain organs. For example, radioactive iodine-131 collects in the thyroid gland (see Figure 5).[55] As each radioisotope decays, it gives off radiation (such as

54 http://www.jpl.nasa.gov/history/index_beginnings.htm
55 http://www.fas.org/irp/imint/docs/rst/Intro/Part2_26d.html

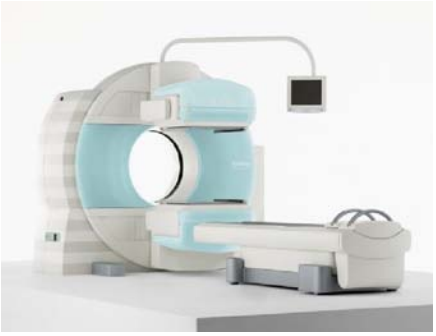

Figure 4: The Siemens Symbia SPECT/CT scanner. Image Credit: Impact Scan.

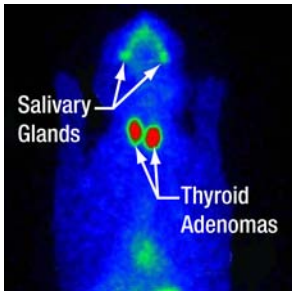

Figure 5: In this SPECT scintigram, the radioisotope has selectively concentrated at abnormal areas in the thyroid of a cat.

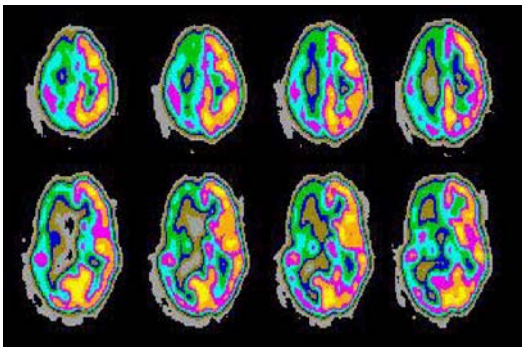

Figure 6: A PET image of an epilepsy patient.

gamma rays), which can be observed by a gamma ray camera or detector. Variations in radiation intensity in the body will activate film or a detector array to create an image. Typically, the radioisotopes usually have relatively short half-lives and decay rapidly, which helps to minimize the exposure to damaging radiation. In general, total doses are very low.

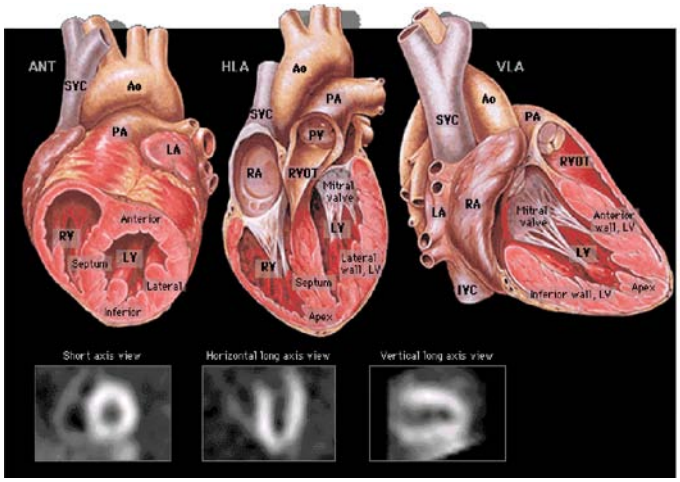

Two examples of high-powered imaging tools in nuclear medicine that use the tomographic approach are the Single Photon Emission Computed Tomography (SPECT) and Positron Emission Tomography (PET) Scanners. These instruments are especially suited to monitoring dynamic processes like cell metabolism or blood flow in the heart and lungs. Both use a gamma ray camera to detect gamma ray photons emitted from the radioisotopes used in the body. In each slice of Figure 6, PET images reveal changes in blood flow that are correlated with epilepsy in the right side of a patient's brain. SPECT technology is commonly used in brain scans but it can also be used to observe other organs such as the heart. The image that is acquired with a gamma camera or SPECT is called a scintigram. Figure 7 and 8 show how SPECT imagery can be useful in visualizing along each axis of the heart and brain to compare its internal structure and function.

Figure 7: In this nuclear myocardial perfusion tomogram, the SPECT images are compared with drawings that are similar in cross sectional view. Image Credit: Yale School of Medicine.

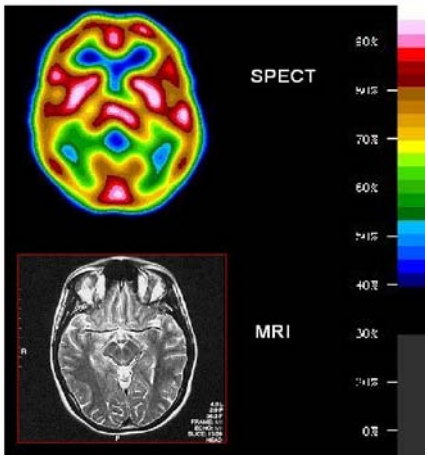

Figure 8: In this normal brain, SPECT and MRI transverse images can be used to compare structure and function. Image Credit: Dr. Robert Kohn.

Magnetic Resonance Imaging

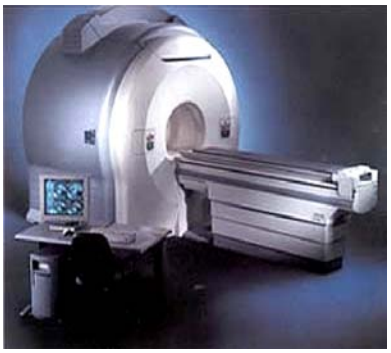

Figure 9: An MRI scanner.

Not all medical imaging tools use X-rays or gamma rays. Magnetic Resonance Imaging (MRI) scans use low energy radio waves and strong magnetic fields to excite magnetic resonance in tissue atoms. MRI scans are commonly used to differentiate subtle differences within soft tissue regions of the body (differences in concentrations of water and fat give rise to different MRI signals in these regions). As in CT scan, all or part of the patient's body is placed inside a large cylinder during the MRI. A strong magnetic field is applied, which causes some of the molecules in the patient to align themselves along the direction of the field. This causes the hydrogen-containing compounds within the body to resonate at radio-frequency signals, which are picked up by a detector. A computer converts it to an image, which can be color-coded. In some cases, it is useful to combine MRI imagery with SPECT scintigrams to compare anatomical structures with their function (see Figure 8).

Radiation Therapy

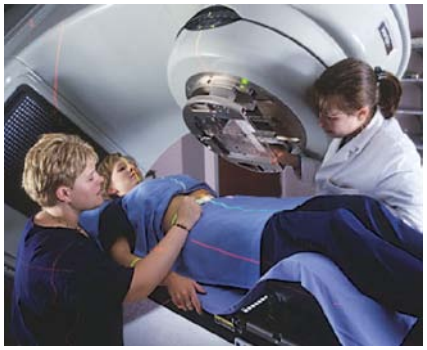

Figure 10: Radiation therapy uses radiation to treat disease. Image Credit: Mayo Clinic.

When surgery alone cannot entirely remove a cancerous tumor, radiation therapy is sometimes used in conjunction with the surgery. Intraoperative radiation therapy (IORT) delivers a high dose of radiation to cancerous tumors while they are exposed during surgery. Other techniques like three-dimensional conformal radiation therapy (3-D CRT) use radiation only. In 3-D CRT (also known as gamma-knife surgery), computers with specialized software use the information from CT Scans or MRIs to create beams of radiation that conform to the shape of a tumor. Once the exact location, size, and shape of the tumor is known, the computer instructs the linear accelerator to bombard the tumor with the conformal radiation. This technique is particularly useful in treating prostate cancer, lung cancer and certain brain tumors. Another example of conformal radiation therapy is Intensity-Modulated Radiation Therapy (IMRT), which precisely varies the intensity of the radiation beams used during treatment. Greater radiation intensity is directed at larger areas of the tumor, while weaker beams are directed to smaller areas of the tumor. This helps to reduce the amount of radiation used and limits the amount of radiation exposure to healthy tissue. In some cases, radiation is also combined with heat in treatments to kill cancer.

Brachytherapy

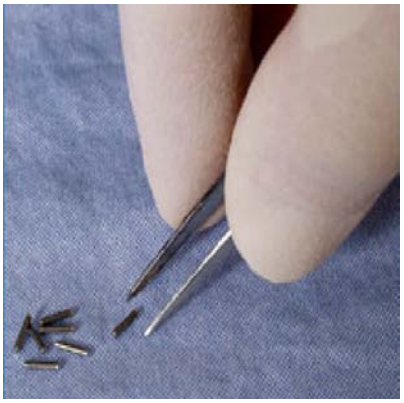

In each of the previously discussed examples, radiation is delivered from a source external to the patient's body. However, there are internal forms of radiation therapy like Brachytherapy, which is designed to deliver a high dose radiation from inside the body. Brachytherapy involves placing a protected source of radiation (such as Iridium-192 or Cesium-131 that has been encased in tubes, wires, or capsules, see Figure 11) directly within the tumor or very near to it.

Figure 11: Tiny capsules filled with Cesium-131 are implanted in or near a tumor. X-rays emitted by the cesium kill the cancer cells. Image Credit: Pacific Northwest National Lab.

Side Effects of Radiation Therapy

Exposure to radiation can cause negative side effects, ranging from dry mouth, difficulty swallowing, changes in taste, nausea, vomiting, diarrhea, irritated skin, hair loss, chest tightness, cough, shortness of breath, fatigue, or ear aches. In addition, physiological complications like bone marrow suppression may result. This can cause anemia, low white blood cell count, and low platelet count. Secondary malignancies or treatment-associated cancers can sometimes occur in patients years after radiation therapy. Some patients experience damage to healthy tissues that leads to cognitive impairment, or the loss of the ability to remember, learn, and complete certain tasks. As a result, a great deal of research focuses on maximizing the benefits of tumor killing radiation while minimizing its effects on healthy tissue surrounding the tumor. It is important to note that the location and intensity of radiation exposure affects the nature of negative side effects.

$$t = \frac{1}{\lambda} \ln\left(1 + \frac{D}{P}\right)$$

Where t is the age of the rock or mineral specimen,
D is the number of atoms of a daughter product today,
P is the number of atoms of the parent isotope today,
ln is the natural logarithm (logarithm to base e), and,
λ is the appropriate decay constant.

The decay constant for each parent isotope is related to its half-life, $t^{1/2}$ by the following expression: $t^{1/2} = \frac{\ln 2}{\lambda}$

Figure 12: The half-life of naturally occurring radioactive substances in a sample can be used to determine the age of the sample. Image Credit: USGS.

Biotechnological and Chemical Uses

There is a great deal of ongoing biochemical research that uses radiation sources. Much of this work investigates the molecular mechanisms responsible for biological processes. For example, scientists use high-intensity X-ray beams in crystallography to produce images of the crystal structures[56] of biochemicals such as the flavin-containing monooxygenase seen in Figure 12. By studying the crystal structure of biochemicals, scientists are able to create step-by-step snapshots of chemicals at different stages of catalytic action. Crystallography is also used to create three-dimensional structures of particular proteins with the purpose of designing drugs that interact specifically with these proteins. Other researchers use radioactive isotopes in chemistry labs to track the path a chemical follows during a chemical reaction. To accomplish this, radioactive isotopes are incorporated into reactants, the chemicals are mixed, and the reaction is carefully monitored over time. This procedure is particularly useful for tracing underground rivers, following blood supply to a brain tumor, visualizing brain function itself, or the development of an embryo.

Radiometric Dating

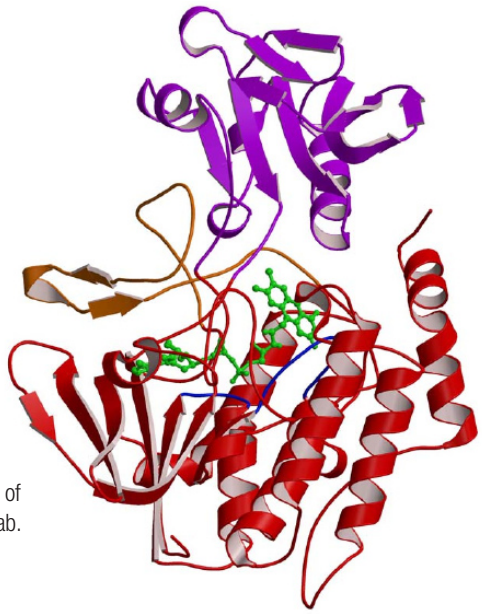

Figure 13: Radiation can be used to learn about the shape of enzymes. Image Credit: Brookhaven National Lab.

Radiometric dating is a technique used to date both physical and biological matter. It is based on knowing the decay rates of naturally occurring isotopes. Radioactive decay is a spontaneous process in which an unstable atom emits particles (electrons or much heavier alpha particles–helium nuclei) from its nucleus to create a different form (an isotope) of the same element. The rate of decay is expressed in terms of an isotope's half-life, or the time it takes for one-half of the radioactive isotope in a sample to decay. Most radioactive isotopes have rapid rates of decay (short half-lives) and lose their radioactivity within a few days or years. Some isotopes decay much more slowly over millions or billions of years, and serve scientists as "geologic clocks."[57] Geologists can determine the age of a geologic formation or fossil by using a mathematical formula in Figure 13.[58]

56 http://www.bnl.gov/bnlweb/pubaf/pr/PR_display.asp?prID=06-76
57 http://pubs.usgs.gov/gip/geotime/radiometric.html
58 http://pubs.usgs.gov/gip/geotime/radiometric.html

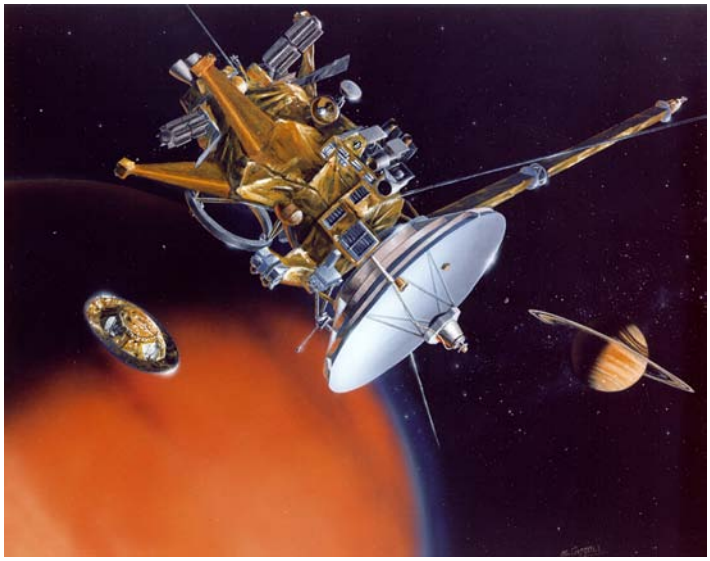

Figure 14: The Cassini spacecraft.

Consumer Products

Many common consumer products are manufactured with, or naturally contain, radioactive material. Examples include smoke detectors, watches, clocks, ceramics, glass, camera lenses, fertilizers, and gas lantern mantles. Foods that have a low sodium salt substitute may contain potassium-40. In the 1920s, some products were sold as radium-containing "cure-alls!"

Power Sources

Heat produced from the decay of radioactive substances can be used to generate electricity by means of radioisotope thermoelectric generators (RTGs). The Pioneer, Viking, Voyager, Galileo, Ulysses, and Cassini (Figure 14)[59] spacecrafts all used this technology.[60] On larger scales, electrical energy can also be produced through fission of radioactive materials like Uranium 238.

Sterilization and Food Irradiation

In biology or tissue culture laboratories, UV radiation is an essential part of everyday operations in facilities that require sterile conditions during cell plating, tissue handling, or specimen transfer. Prior to sensitive operations, UV radiation is used to sterilize surfaces to ensure clean working conditions before the operations begin. Notice the bright blue light in the picture in Figure 15. It is a UV light inside a laminar flow hood. When it is turned on, the internal work volume of the hood is being sterilized.

One method of preserving fresh or packaged food is to expose it to ionizing radiation, which is a process known as cold pasteurization. This process kills any microbes that could cause spoilage or disease to the consumer. Food sterilization by radiation is the most studied food preservation process and has been shown to be safe and reliable.

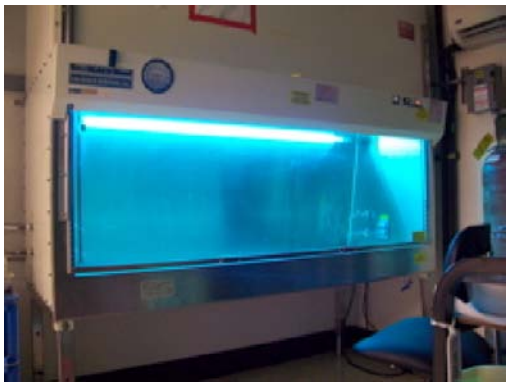

Figure 15: UV lights inside a laminar flow hood at NASA Ames.

59 http://solarsystem.nasa.gov/multimedia/gallery.cfm?Category=Spacecraft&Page=15
60 http://nuclear.energy.gov/space/neSpace2a.html

Glossary

Acute exposure is short-term, high-level exposure to radiation. The effects of acute radiation exposure become more severe as the exposure increases. Health effects from acute exposure to radiation usually appear quickly. The physical response is called radiation sickness, or radiation poisoning.

The **Central Nervous System (CNS)** is the brain and the spinal cord. You use this system to think and to take action. The CNS helps to coordinate muscle and organ activity, and monitor input from your senses.

Chronic exposure is long-term, low-level exposure to radiation. Higher levels of radiation exposure make these health effects more likely to occur, but do not influence the type or severity of the effect. Examples of health effects from chronic radiation damage include cancer, leukemia, and genetic changes.

Chromosomes are the forms in which genetic information, DNA (deoxyribonucleic acid), are packaged in our cells. Human cells contain 23 pairs of chromosomes. Each chromosome contains a single long thread of DNA, wrapped around proteins that help keep the DNA organized within the cell. The blueprint for life (as we know it) is contained within DNA.

Coronal Mass Ejections (CME) are explosions that occur on the surface of the Sun. These eruptions release massive amounts of energy out into space in the form of X-rays, gamma rays, and streams of protons and electrons called solar particle events. CME can be very harmful to space explorers.

DNA (deoxyribonucleic acid) is the molecule that encodes genetic information in cells. DNA consists of two strands of alternating phosphate and deoxyribose sugar molecules zipped together by pairs of nucleotide bases. The four nucleotides in DNA contain the bases adenine (A), guanine (G), cytosine (C), and thymine (T). In nature, base pairs form only between A and T and between G and C; thus the base sequence of each single strand can be deduced from that of its partner.

Galactic Cosmic Radiation (GCR) are charged particles moving at nearly the speed of light. They can cause damage as they pass through matter and can pass practically unimpeded through a typical spacecraft or the skin of an astronaut. GCR consists mostly of protons (nuclei of hydrogen atoms), some alpha particles (helium nuclei), and lesser amounts of nuclei of carbon, nitrogen, oxygen, and heavier atoms. During solar maximum, GCR passing through our solar system is deflected (lessened) because changes in the Sun's magnetic field due to solar flares and coronal mass ejections. GCR can be very harmful to space explorers.

Hematopoietic syndrome refers to the symptoms caused by the effects of radiation on blood producing organs (spleen, lymph nodes, and bone marrow). Damage to these organs can cause a shortage of white blood cells, red blood cells, and platelets, which can lead to anemia, bleeding, fatigue, weakness, and infections.

Prodromic syndrome refers to the initial symptoms (nausea, vomiting, and diarrhea) that indicate radiation poisoning.

Solar Cycle is the 11-year cycle of the Sun. During this period, the Sun varies in activity, producing large numbers of sunspots at solar maximum, and few during solar minimum. Solar maximum returns approximately every 11 years.

Solar Maximum is the period of greatest solar activity during the Sun's 11-year solar cycle. During solar maximum, the Sun is highly active and has many sunspots. Its magnetic field is more able to effectively shield the inner solar system from galactic cosmic radiation, but numerous solar flares and coronal mass ejections with harmful particle radiation are common.

Solar Minimum is the period of least solar activity during the Sun's 11-year solar cycle. During solar minimum, the Sun is relatively inactive and has few sunspots. Its magnetic field is unable to effectively shield the inner solar system from galactic cosmic radiation. Solar flares and coronal mass ejections are rare or absent.

Space Faring:
The Radiation Challenge
EDUCATOR REPLY CARD

To achieve America's goals in Educational Excellence, it is NASA's mission to develop supplementary instructional materials and curricula in science, mathematics, geography, and technology. NASA seeks to involve the educational community in the development and improvement of these materials. Your evaluation and suggestions are vital to continually improving NASA educational materials.

Please take a moment to respond to the statements and questions below. You can submit your response through the Internet or by mail. Send your reply to the following Internet address:

https://neeis.gsfc.nasa.gov/JDbGenie/vol1/htdocs/edcats/rhsf_edu_reply_card.html

You will then be asked to enter your data at the appropriate prompt.

Otherwise, please return the reply card by mail. Thank you.

1. With what grades did you use the educator guide?
   Number of Teachers/Faculty:
   _____ K-4 _____ 5-8 _____ 9-12 _____ Community College
   College/University - _____ Undergraduate _____ Graduate

   Number of Students:
   _____ K-4 _____ 5-8 _____ 9-12 _____ Community College
   College/University - _____ Undergraduate _____ Graduate

   Number of Others:
   _____ Administrators/Staff _____ Parents _____ Professional Groups
   _____ General Public _____ Civic Groups _____ Other

2. What is your home 5- or 9-digit zip code? –

3. This is a valuable educator guide?
   ❑ Strongly Agree ❑ Agree ❑ Neutral ❑ Disagree ❑ Strongly Disagree

4. The information provided in the product is relevant to my role in education.
   ❑ Strongly Agree ❑ Agree ❑ Neutral ❑ Disagree ❑ Strongly Disagree

Fold along line and tape closed.

5. How would you rate the effectiveness of the product in teaching the intended standards.
   ❑ Excellent ❑ Good ❑ Average ❑ Poor ❑ Very Poor

6. How did you use this educator guide?
   ❑ Background Information
   ❑ Demonstrate NASA Materials
   ❑ Group Discussions
   ❑ Integration Into Existing Curricula
   ❑ Lecture
   ❑ Team Activities
   ❑ Critical Thinking Tasks
   ❑ Demonstration
   ❑ Hands-On Activities
   ❑ Interdisciplinary Activity
   ❑ Science and Mathematics Standards Integration
   ❑ Other: Please specify:

7. Where did you learn about this educator guide?
   ❑ NASA Educator Resource Center
   ❑ NASA Central Operation of Resources for Educators (CORE)
   ❑ Institution/School System
   ❑ Fellow Educator
   ❑ Workshop/Conference
   ❑ Other: Please specify:

8. What features of this educator guide did you find particularly helpful?

9. How can we make this educator guide more effective for you?

10. Additional comments:

Today's Date:

Please Place
Stamp Here
Post Office
Will Not Deliver
Without Proper
Postage

MARSHALL SPACE FLIGHT CENTER
ACADEMIC AFFAIRS OFFICE
HS30
C/O INFORMAL EDUCATION
HUNTSVILLE, AL 35812

Fold along line and tape closed.

National Aeronautics and Space Administration

George C. Marshall Space Flight Center
Huntsville, AL 35812
www.nasa.gov/marshall

www.nasa.gov

8-383128